DATE : 23/06/2024

Test Booklet Code

C1

Answers & Solutions

for

Time : 3 hrs. 20 Min.

M.M. : 720

Re-Examination of NEET (UG)-2024

Important Instructions:

1. The test is of **3 hours 20 minutes** duration and the Test Booklet contains **200** multiple-choice questions (four options with a single correct answer) from **Physics, Chemistry and Biology (Botany and Zoology)**. 50 questions in each subject are divided into **two Sections (A and B)** as per details given below:
   (a) **Section-A** shall consist of **35 (Thirty-five)** Questions in each subject (Question Nos-1 to 35, 51 to 85, 101 to 135 and 151 to 185). All Questions are compulsory.
   (b) **Section-B** shall consist of **15 (Fifteen)** questions in each subject (Question Nos- 36 to 50, 86 to 100, 136 to 150 and 186 to 200). In **Section B**, a candidate needs to **attempt any 10 (Ten)** questions out of **15 (Fifteen)** in each subject.
   Candidates are advised to read all 15 questions in each subject of Section B before they start attempting the question paper. In the event of a candidate attempting more than ten questions, **the first ten questions answered by the candidate shall be evaluated**.
2. Each question carries **4 marks**. For each correct response, the candidate will get **4 marks**. For each incorrect response, **one mark** will be deducted from the total scores. **The maximum marks are 720**.
3. Use **Blue / Black Ball Point Pen only** for writing particulars on this page / marking responses on Answer Sheet.
4. Rough work is to be done in the space provided for this purpose in the Test Booklet only.
5. On completion of the test, the candidate must **hand over the Answer Sheet (ORIGINAL and OFFICE copy) to the Invigilator** before leaving the Room / Hall. The candidates are allowed to take away this Test Booklet with them.
6. **The CODE for this Booklet is C1. Make sure that the CODE printed on the Original Copy of the Answer Sheet is the same as that on this Test Booklet**. In case of discrepancy, the candidate should immediately report the matter to the Invigilator for replacement of both the Test Booklet and the Answer sheet.
7. The candidates should ensure that the Answer Sheet is not folded. Do not make any stray marks on the Answer Sheet. Do not write your Roll No. anywhere else except in the specified space in the Test Booklet/Answer Sheet.
8. Use of white fluid for correction is **NOT** permissible on the Answer Sheet.
9. Each candidate must show on-demand his/her Admission Card to the Invigilator.
10. No candidate, without special permission of the Centre Superintendent or Invigilator, would leave his/her seat.
11. Use of Electronic/Manual Calculator is prohibited.
12. The candidates are governed by all Rules and Regulations of the examination with regard to their conduct in the Examination Room / Hall. All cases of unfair means will be dealt with as per Rules and Regulations of this examination.
13. **No part of the Test Booklet and Answer Sheet shall be detached under any circumstances.**
14. The candidates will write the Correct Test Booklet Code as given in the Test Booklet / Answer Sheet in the Attendance Sheet.

PHYSICS

SECTION-A

1. The magnetic potential energy, when a magnetic bar of magnetic moment $\vec{m}$ is placed perpendicular to the magnetic field $\vec{B}$ is

(1) $-\frac{mB}{2}$ (2) Zero

(3) $-mB$ (4) mB

Answer (2)

Sol. Potential energy stored in external magnetic field is given by $U = -\vec{m}\cdot\vec{B}$

$\because$ Angle between $\vec{m}$ and $\vec{B}$ is 90°

$\therefore$ $U = -mB\cos 90°$

$= 0$

2. A bob is whirled in a horizontal circle by means of a string at an initial speed of 10 rpm. If the tension in the string is quadrupled while keeping the radius constant, the new speed is:

(1) 20 rpm (2) 40 rpm

(3) 5 rpm (4) 10 rpm

Answer (1)

Sol. In horizontal circular motion,

$T = m\omega^2 r$

For constant m and r, $T \propto \omega^2$

$T' = 4T$ (Given)

$\Rightarrow$ $\omega' = 2\omega$

= 20 rpm

3. A metal cube of side 5 cm is charged with 6 μC. The surface charge density on the cube is

(1) 0.125×10^{-3} C m^{-2} (2) 0.25×10^{-3} C m^{-2}

(3) 4×10^{-3} C m^{-2} (4) 0.4×10^{-3} C m^{-2}

Answer (4)

Sol. $\Rightarrow$ In metal all the charge is present on surface.

$Q = 6\ \mu C$

Total surface area $S = 6a^2$

$= 6 \times (5 \times 10^{-2})^2$

$= 6 \times 25 \times 10^{-4}$

$= 150 \times 10^{-4}$ m^2

Surface charge density $\sigma = \frac{Q}{S}$

$= \frac{6\times10^{-6}}{150\times10^{-4}}$

$= 0.4 \times 10^{-3}$ C m^{-2}

4. The incorrect relation for a diamagnetic material (all the symbols carry their usual meaning and ε is a small positive number) is

(1) $\mu < \mu_0$

(2) $0 \le \mu_r < 1$

(3) $-1 \le \chi < 0$

(4) $1 < \mu_r < 1 + \varepsilon$

Answer (4)

Sol. For diamagnetic material,

$0 \le \mu_r < 1$

$\chi = \mu_r - 1$

$\Rightarrow -1 \le \chi < 0$

$\mu_r = \dfrac{\mu}{\mu_0}$

$\Rightarrow \mu < \mu_0 \quad (\because \mu_r < 1)$

5.

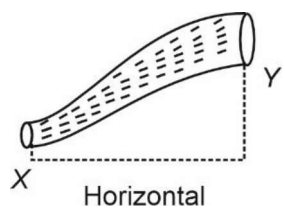

An ideal fluid is flowing in a non-uniform cross-sectional tube *XY* (as shown in the figure) from end *X* to end *Y*. If K_1 and K_2 are the kinetic energy per unit volume of the fluid at *X* and *Y* respectively, then the correct option is :

(1) $K_1 = K_2$

(2) $2K_1 = K_2$

(3) $K_1 > K_2$

(4) $K_1 < K_2$

Answer (3)

Sol. According to Bernoulli's principle,

Kinetic energy per unit volume + Potential energy per unit volume + Pressure = Constant

$\frac{1}{2}\rho V^2 + \rho gh + P =$ constant

Apply Bernoulli's principle at point *X* and *Y*,

$P + K_1 + \rho g\,(0) = P + K_2 + \rho g\,(h)$

$K_1 = K_2 + \rho gh$

$K_1 > K_2$

6. The escape velocity for earth is *v*. A planet having 9 times mass that of earth and radius, 16 times that of earth, has the escape velocity of:

(1) $\dfrac{v}{3}$

(2) $\dfrac{2v}{3}$

(3) $\dfrac{3v}{4}$

(4) $\dfrac{9v}{4}$

Answer (3)

Sol. Escape velocity of object from planet is given by

$$(v_e)_p = \sqrt{\frac{2GM_p}{R_p}}$$

$$\therefore \quad (v_e)_p \propto \sqrt{\frac{M_p}{R_p}}$$

Now, $M_p = 9M_e$ and $R_p = 16R_e$ (given)

$$\frac{(v_e)_p}{(v_e)_e} = \sqrt{\frac{M_p}{R_p} \times \frac{R_e}{M_e}} = \sqrt{\frac{9M_e}{16R_e} \times \frac{R_e}{M_e}} = \sqrt{\frac{9}{16}} = \frac{3}{4}$$

$$\Rightarrow \quad (v_e)_p = \frac{3}{4}v$$

7. An electron and an alpha particle are accelerated by the same potential difference. Let λ_e and λ_α denote the de-Broglie wavelengths of the electron and the alpha particle, respectively, then:

(1) $\lambda_e > \lambda_\alpha$
(2) $\lambda_e = 4\lambda_\alpha$
(3) $\lambda_e = \lambda_\alpha$
(4) $\lambda_e < \lambda_\alpha$

Answer (1)

Sol. de-Broglie wavelength is given by

$$\lambda = \frac{h}{p} = \frac{h}{\sqrt{2mqV}}$$

For same potential difference

$$\lambda \propto \frac{1}{\sqrt{mq}}$$

$$\frac{\lambda_\alpha}{\lambda_e} = \sqrt{\frac{m_e q_e}{m_\alpha q_\alpha}}$$

$\because m_\alpha >>> m_e$

$\lambda_e > \lambda_\alpha$

8. An object moving along horizontal x-direction with kinetic energy 10 J is displaced through $x = (3\hat{i})$ m by the force $\vec{F} = (-2\hat{i} + 3\hat{j})$N. The kinetic energy of the object at the end of the displacement x is

(1) 10 J
(2) 16 J
(3) 4 J
(4) 6 J

Answer (3)

Sol. Work energy theorem,

$W_{all} = \Delta$ K.E (W_{all} = work done by all forces)

$\Rightarrow K_f - K_i = \vec{F} \cdot \Delta\vec{x}$

$\Rightarrow K_f - 10 = (-2\hat{i} + 3\hat{j}).(3\hat{i})$

$K_f - 10 = -6$

$K_f = 4$ J

9. An object falls from a height of 10 m above the ground. After striking the ground it loses 50% of its kinetic energy. The height upto which the object can rebounce from the ground is:

(1) 7.5 m
(2) 10 m
(3) 2.5 m
(4) 5 m

Answer (4)

Sol. K.E. just before striking the ground $K_1 = mgh_1 = mg(10)$

K.E. just after striking the ground $= K_1 - \frac{50}{100}K_1 = \frac{50}{100}K_1 = \frac{K_1}{2} = K_2$

Now, $K_2 = mgh_2$

$\Rightarrow \frac{K_1}{2} = mgh_2$

$\Rightarrow \frac{mg(10)}{2} = mgh_2 \Rightarrow h_2 = 5 \text{ m}$

10.

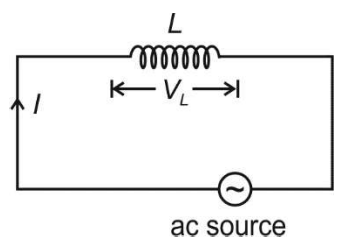

In the circuit shown below, the inductance L is connected to an ac source. The current flowing in the circuit is $I = I_0\sin\omega t$. The voltage drop (V_L) across L is

(1) $\omega L\, I_0\sin\omega t$
(2) $\frac{I_0}{\omega L}\sin\omega t$
(3) $\frac{I_0}{\omega L}\cos\omega t$
(4) $\omega L\, I_0\cos\omega t$

Answer (4)

Sol. V_L leads current I by $\frac{\pi}{2}$

$\therefore\ V_L = V_0\sin\left(\omega t + \frac{\pi}{2}\right)$ $(\because I = I_0\sin\omega t)$

$V_0 = I_0X_L$

$\Rightarrow\ V_L = I_0X_L\cos(\omega t) = I_0\omega L\cos(\omega t)$

11. A 12 pF capacitor is connected to a 50 V battery, the electrostatic energy stored in the capacitor in nJ is

(1) 15
(2) 7.5
(3) 0.3
(4) 150

Answer (1)

Sol. Electrostatic energy stored $U = \frac{1}{2}CV^2$

$= \frac{1}{2} \times 12 \times 10^{-12} \times (50)^2$

$= 6 \times 25 \times 10^{-10}$

$= 15 \times 10^{-9}$ J

= 15 nJ

12. A uniform wire of diameter d carries a current of 100 mA when the mean drift velocity of electrons in the wire is v. For a wire of diameter $\frac{d}{2}$ of the same material to carry a current of 200 mA, the mean drift velocity of electrons in the wire is

(1) $4v$ (2) $8v$

(3) v (4) $2v$

Answer (2)

Sol. current $i = nAv_de$ (v_d = mean drift velocity)

$= n\left(\frac{\pi D^2}{4}\right)v_de$

$\therefore\ i \propto D^2v_d$

$\frac{100}{200} = \frac{(d)^2}{\left(\frac{d}{2}\right)^2} \times \frac{v}{v'}$

$\Rightarrow\ v' = 2 \times 2^2v = 8v$

13. In an electrical circuit, the voltage is measured as V = (200 ± 4) volt and the current is measured as I = (20 ± 0.2) A. The value of the resistance is:

(1) (10 ± 4.2) Ω (2) (10 ± 0.3) Ω

(3) (10 ± 0.1) Ω (4) (10 ± 0.8) Ω

Answer (2)

Sol. $R = \frac{V}{I} = \frac{200}{20} = 10\ \Omega$

$\frac{\Delta R}{R} = \frac{\Delta V}{V} + \frac{\Delta I}{I} = \frac{4}{200} + \frac{0.2}{20} = \frac{4+2}{200} = \frac{6}{200}$

$\Rightarrow\ \Delta R = \frac{6}{200} \times R = \frac{6}{20} = \frac{3}{10} = 0.3\ \Omega$

$\therefore$ Resistance = $R \pm \Delta R$ = (10 ± 0.3) Ω

14. A step up transformer is connected to an ac mains supply of 220 V to operate at 11000 V, 88 watt. The current in the secondary circuit, ignoring the power loss in the transformer, is

(1) 8 mA (2) 4 mA

(3) 0.4 A (4) 4 A

Answer (1)

Sol. In secondary circuit, $P = Vi$

$\Rightarrow$ 88 = 11000 i

$\Rightarrow$ $i = \dfrac{88}{11\times10^3} = 8\times10^{-3}$ A

$\Rightarrow$ i = 8 mA

15. A particle is moving along x-axis with its position (x) varying with time (t) as $x = \alpha t^4 + \beta t^2 + \gamma t + \delta$. The ratio of its initial velocity to its initial acceleration, respectively, is:

(1) $2\alpha : \delta$ (2) $\gamma : 2\delta$

(3) $4\alpha : \beta$ (4) $\gamma : 2\beta$

Answer (4)

Sol. Position of particle, $x = \alpha t^4 + \beta t^2 + \gamma t + \delta$

Velocity $v = \dfrac{dx}{dt} = 4\alpha t^3 + 2\beta t + \gamma$

Initial velocity = $v(t = 0) = \gamma$

Acceleration $a = \dfrac{dv}{dt} = 12\alpha t^2 + 2\beta$

Initial acceleration = $a(t = 0) = 2\beta$

$\therefore \dfrac{v(t=0)}{a(t=0)} = \dfrac{\gamma}{2\beta}$

16.

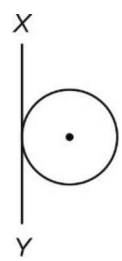

The radius of gyration of a solid sphere of mass 5 kg about XY is 5 m as shown in figure. The radius of the sphere is $\dfrac{5x}{\sqrt{7}}$ m, then the value of x is:

(1) 5 (2) $\sqrt{2}$

(3) $\sqrt{3}$ (4) $\sqrt{5}$

Answer (4)

Sol. $I_{XY} = I_{CM} + MR^2 = \dfrac{2}{5}MR^2 + MR^2 = \dfrac{7}{5}MR^2 = \dfrac{7}{5}\times5R^2 = 7R^2$ … (1)

$I_{XY} = MK^2 = 5\times5^2$ …(2)

$\therefore$ $5 \times 5^2 = 7 \times R^2$ [From (1) and (2)]

$\Rightarrow$ $R = \sqrt{\dfrac{5}{7}}\times5 = \dfrac{5x}{\sqrt{7}}$ (Given)

$\therefore$ $x = \sqrt{5}$

17.

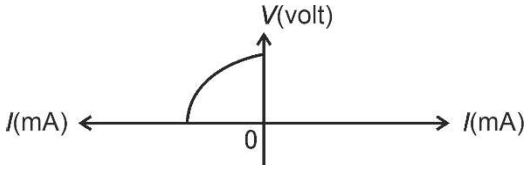

The I-V characteristics shown above are exhibited by a

(1) Light emitting diode
(2) Zener diode
(3) Photodiode
(4) Solar cell

Answer (4)

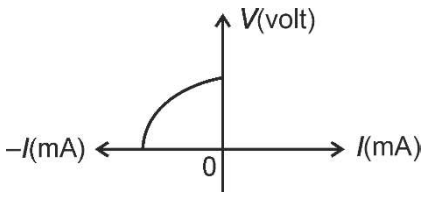

Sol. The I-V characteristics of solar cell is

18.

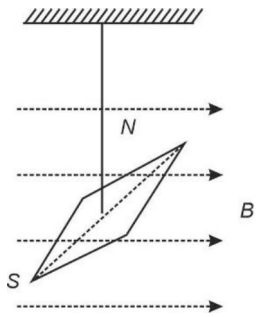

The magnetic moment and moment of inertia of a magnetic needle as shown are, respectively, 1.0×10^{-2} A m^2 and $\frac{10^{-6}}{\pi^2}$ kg m^2. If it completes 10 oscillations in 10 s, the magnitude of the magnetic field is

(1) 0.4 T
(2) 4 T
(3) 0.4 mT
(4) 4 mT

Answer (3)

Sol. Time period of oscillation of magnet inside the magnetic field $T = 2\pi\sqrt{\frac{I}{MB}}$

$$T = \frac{t}{n} = \frac{10}{10} = 1\,\text{s}$$

$$1 = 2\pi\sqrt{\frac{10^{-6}}{\pi^2 \times 1.0 \times 10^{-2} \times B}}$$

$$\frac{1}{4} = \frac{10^{-4}}{B} \Rightarrow B = 0.4\ \text{mT}$$

19. The capacitance of a capacitor with charge q and a potential difference V depends on

(1) both q and V
(2) the geometry of the capacitor
(3) q only
(4) V only

Answer (2)

Sol. Capacitance of capacitor $C = \frac{A\varepsilon_0}{d}$

so capacitance of capacitor is independent of charge (q) and potential (V), it depends on geometry of the capacitor and medium between plates of the capacitor.

20. Given below are two statements:

Statement I : Image formation needs regular reflection and/or refraction.

Statement II : The variety in colour of objects we see around us is due to the constituent colours of the light incident on them.

In the light of the above statements, choose **the most appropriate** answer from the options given below :

(1) Statement I is correct but statement II is incorrect

(2) Statement I is incorrect but Statement II is correct

(3) Both Statement I and Statement II are correct

(4) Both Statement I and Statement II are incorrect

Answer (3)

Sol. • Regular reflection is necessary for image formation, that is why we can see our image in a mirror but not in wall.

Different colours in white light as its constituent are responsible for the variety in colour of objects.

21. A uniform metal wire of length l has 10 Ω resistance. Now this wire is stretched to a length $2l$ and then bent to form a perfect circle. The equivalent resistance across any arbitrary diameter of that circle is

(1) 10 Ω (2) 5 Ω

(3) 40 Ω (4) 20 Ω

Answer (1)

Sol. $R_0 = 10\ \Omega$

After stretching its length upto $2l$

$R_1 = n^2R_0$

$= 4R_0$

$= 40\ \Omega$

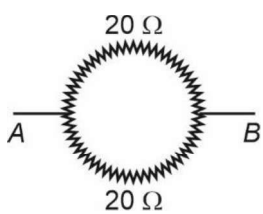

$$R_{AB} = \frac{20 \times 20}{20 + 20} = 10\ \Omega$$

22. The spectral series which corresponds to the electronic transition from the levels n_2 = 5, 6,... to the level n_1 = 4 is

(1) Pfund series (2) Brackett series

(3) Lyman series (4) Balmer series

Answer (2)

Sol. The spectral series which corresponds to the electronic transition from the levels n_2 = 5, 6,... to n_1 = 4 is Brackett series.

23. Given below are two statements: One is labelled as **Assertion A** and the other is labelled as **Reason R.**

Assertion A: Houses made of concrete roofs overlaid with foam keep the room hotter during summer.

Reason R: The layer of foam insulation prohibits heat transfer, as it contains air pockets.

In the light of the above statements, choose the **correct** answer from the options given below.

(1) **A** is true but **R** is false.

(2) **A** is false but **R** is true.

(3) Both **A** and **R** are true and **R** is the correct explanation of **A**.

(4) Both **A** and **R** true but **R** is NOT the correct explanation of **A**.

Answer (2)

Sol. Layer of foam create an insulation which prohibits heat transfer, and hence roofs of houses containing foam keep room cooler during summer.

24. A particle executing simple harmonic motion with amplitude A has the same potential and kinetic energies at the displacement

(1) $2\sqrt{A}$

(2) $\frac{A}{2}$

(3) $\frac{A}{\sqrt{2}}$

(4) $A\sqrt{2}$

Answer (3)

Sol. Potential energy = $\frac{1}{2}kx^2$

Kinetic energy = $\frac{1}{2}kA^2 - \frac{1}{2}kx^2$

According to given condition

$$\frac{1}{2}kx^2 = \frac{1}{2}kA^2 - \frac{1}{2}kx^2$$

$$k2x^2 = kA^2$$

$$x^2 = \frac{A^2}{2}$$

$$x = \frac{A}{\sqrt{2}}$$

25. Two slits in Young's double slit experiment are 1.5 mm apart and the screen is placed at a distance of 1 m from the slits. If the wavelength of light used is 600×10^{-9} m then the fringe separation is

(1) 4×10^{-5} m

(2) 9×10^{-8} m

(3) 4×10^{-7} m

(4) 4×10^{-4} m

Answer (4)

Sol. Fringe width = Fringe separation (β) = $\frac{\lambda D}{d}$

$$\Rightarrow \quad \beta = \frac{600 \times 10^{-9} \times 1}{1.5 \times 10^{-3}} = \frac{6 \times 10^{-7}}{1.5 \times 10^{-3}} = 4 \times 10^{-4} \text{ m}$$

26. Water is used as a coolant in a nuclear reactor because of its

(1) high thermal expansion coefficient
(2) high specific heat capacity
(3) low density
(4) low boiling point

Answer (2)

Sol. Water is used as a coolant in nuclear reactor because of its high specific heat capacity.

27. The pitch of an error free screw gauge is 1 mm and there are 100 divisions on the circular scale. While measuring the diameter of a thick wire, the pitch scale reads 1 mm and 63rd division on the circular scale coincides with the reference line. The diameter of the wire is:

(1) 1.63 cm
(2) 0.163 cm
(3) 0.163 m
(4) 1.63 m

Answer (2)

Sol. Least count of screw gauge = $\dfrac{\text{Pitch}}{\text{No. of divisions on circular scale}}$

$\Rightarrow$ Least count = $\dfrac{1}{100} = 0.01\,\text{mm}$

Final reading = MSR + CSR × L.C.

= 1 mm + (63) (0.01) mm

= 1.63 mm

= 0.163 cm

28. Let us consider two solenoids A and B, made from same magnetic material of relative permeability μ_r and equal area of cross-section. Length of A is twice that of B and the number of turns per unit length in A is half that of B. The ratio of self inductances of the two solenoids, $L_A : L_B$ is

(1) 1 : 2
(2) 2 : 1
(3) 8 : 1
(4) 1 : 8

Answer (1)

Sol. $L = \mu_0\mu_r \times n \times A \times N$

$$L = \mu_0\mu_r n \times A \times \frac{N}{l} \times l$$

$L = \mu_0\mu_r \times n^2 \times A \times l \quad \Rightarrow L \propto n^2 l$

$$\Rightarrow \quad \frac{L_A}{L_B} = \frac{n_A^2}{n_B^2} \times \frac{l_A}{l_B}$$

$$\Rightarrow \quad \frac{L_A}{L_B} = \frac{1}{4} \times 2 = \frac{1}{2}$$

29. When the output of an OR gate is applied as input to a NOT gate, then the combination acts as a

(1) NAND gate
(2) NOR gate
(3) AND gate
(4) OR gate

Answer (2)

Sol. When the output of an OR gate is applied as input to a NOT gate, then the combination acts as NOR gate.

30. Interference pattern can be observed due to superposition of the following waves:

A. $y = a \sin\omega t$

B. $y = a \sin 2\omega t$

C. $y = a \sin(\omega t - \phi)$

D. $y = a \sin 3\omega t$

Choose the **correct** answer from the options given below.

(1) B and C

(2) B and D

(3) A and C

(4) A and B

Answer (3)

Sol. For interference pattern to be observed the sources must be coherent.

Hence the superposition of waves $y = a \sin(\omega t)$ & $y = a \sin(\omega t - \phi)$ would result in interference.

31. If ϕ is the work function of photosensitive material in eV and light of wavelength of numerical value $\lambda = \frac{hc}{e}$ metre, is incident on it with energy above its threshold value at an instant then the maximum kinetic energy of the photo-electron ejected by it at that instant (Take *h*-Plank's constant, *c*-velocity of light in free space) is (in SI units):

(1) $e + 2\phi$

(2) $2e - \phi$

(3) $e - \phi$

(4) $e + \phi$

Answer (3)

Sol. $(K.E)_{max} = \frac{hc}{\lambda} - \phi_0$

and $\lambda = \frac{hc}{e}$

$\Rightarrow (K.E)_{max} = \frac{hc}{\frac{hc}{e}} - \phi_0$

$\Rightarrow (K.E)_{max} = e - \phi_0 \Rightarrow (K.E.)_{max} = e - \phi$

32. The electromagnetic radiation which has the smallest wavelength are

(1) X-rays

(2) Gamma rays

(3) Ultraviolet rays

(4) Microwaves

Answer (2)

Sol. Among the given options, γ-rays has the smallest wavelength.

33. The equilibrium state of a thermodynamic system is described by

A. Pressure

B. Total heat

C. Temperature

D. Volume

E. Work done

Choose the **most appropriate** answer from the options given below.

(1) A, B and E only

(2) B, C and D only

(3) A, B and C only

(4) A, C and D only

Answer (4)

Sol. Equilibrium state of a thermodynamic system is defined by state variables *P*, *V* and *T*. Work done and total heat are path variables.

34.

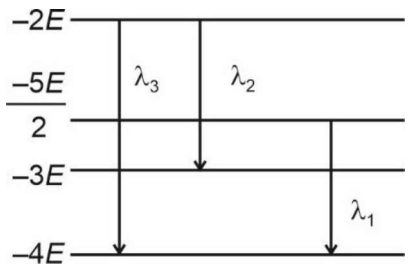

Some energy levels of a molecule are shown in the figure with their wavelengths of transitions. Then:

(1) $\lambda_3 > \lambda_2$, $\lambda_1 = 2\lambda_2$

(2) $\lambda_3 > \lambda_2$, $\lambda_1 = 4\lambda_2$

(3) $\lambda_1 > \lambda_2$, $\lambda_2 = 2\lambda_3$

(4) $\lambda_2 > \lambda_1$, $\lambda_2 = 2\lambda_3$

Answer (4)

Sol. $h\frac{c}{\lambda_1} = \frac{-5E}{2} + 4E = \frac{3}{2}E$ ..(1)

$h\frac{c}{\lambda_2} = -2E + 3E = E$ ...(2)

$h\frac{c}{\lambda_3} = -2E + 4E = 2E$ ...(3)

Comparing (2) and (3)

$\frac{1}{\lambda_3} = \frac{2}{\lambda_2}$ $\lambda_2 = 2\lambda_3$

Comparing (1) and (2)

$3\lambda_1 = 2\lambda_2$ $\lambda_1 < \lambda_2$

35. A box of mass 5 kg is pulled by a cord, up along a frictionless plane inclined at 30° with the horizontal. The tension in the cord is 30 N. The acceleration of the box is (Take g = 10 m s^{-2})

(1) 2 m s^{-2}

(2) Zero

(3) 0.1 m s^{-2}

(4) 1 m s^{-2}

Answer (4)

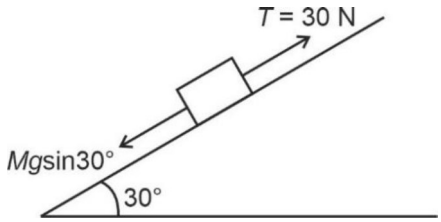

Sol. $T - Mg\sin30 = Ma$

$30 - 5 \times 10 \times \frac{1}{2} = 5a$

$a = 1$ m/s^2

SECTION-B

36. If the ratio of relative permeability and relative permittivity of a uniform medium is 1 : 4. The ratio of the magnitudes of electric field intensity (E) to the magnetic field intensity (H) of an EM wave propagating in that medium is

$\left(\text{Given that } \sqrt{\frac{\mu_0}{\varepsilon_0}} = 120\,\pi\right)$:

(1) $30\pi : 1$

(2) $1 : 120\pi$

(3) $60\pi : 1$

(4) $120\pi : 1$

Answer (3)

Sol. $\frac{\mu_r}{E_r} = \frac{1}{4}$

$$\frac{E}{H} = \frac{E\mu}{B} = v\mu$$

$$= \frac{1}{\sqrt{\mu\varepsilon}}\mu = \sqrt{\frac{\mu}{\varepsilon}} = \sqrt{\frac{\mu_0\mu_r}{\varepsilon_0\varepsilon_r}}$$

$$= \sqrt{\frac{\mu_0}{\varepsilon_0}}\sqrt{\frac{\mu_r}{\varepsilon_r}}$$

$$= 120\pi\left(\frac{1}{2}\right)$$

$$= \frac{60\pi}{1}$$

37. The value of electric potential at a distance of 9 cm from the point charge 4×10^{-7} C is

$\left[\text{Given } \frac{1}{4\pi\varepsilon_0} = 9\times10^9 \text{ N m}^2 \text{ C}^{-2}\right]$:

(1) 4×10^2 V

(2) 44.4 V

(3) 4.4×10^5 V

(4) 4×10^4 V

Answer (4)

Sol. $V = \frac{kq}{r}$

$$= 9\times10^9 \times \frac{4\times10^{-7}}{9\times10^{-2}}$$

$= 4 \times 10^4$ V

38. The displacement of a travelling wave $y = C\sin\frac{2\pi}{\lambda}$ (at – x) where t is time, x is distance and λ is the wavelength, all in S.I. units. Then the frequency of the wave is

(1) $\frac{2\pi\lambda}{a}$

(2) $\frac{2\pi a}{\lambda}$

(3) $\frac{\lambda}{a}$

(4) $\frac{a}{\lambda}$

Answer (4)

Sol. $y = c\sin\frac{2\pi}{\lambda}$ (at – x)

$$y = c\sin\left(\frac{2\pi}{\lambda}\text{at} - \frac{2\pi}{\lambda}x\right)$$

Comparing with $y = A\sin(\omega t - kx)$

$$\omega = 2\pi f = \frac{2\pi a}{\lambda}$$

$$f = \frac{a}{\lambda}$$

39.

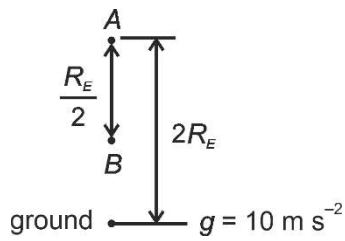

An object of mass 100 kg falls from point A to B as shown in figure. The change in its weight, corrected to the nearest integer is (R_E is the radius of the earth)

(1) 49 N

(2) 89 N

(3) 5 N

(4) 10 N

Answer (1)

Sol. $Mg' = Mg\frac{R^2}{(R+h)^2}$

At A $\quad Mg' = Mg\frac{R^2}{(R+2R)^2} = \frac{Mg}{9}$

At B $\quad Mg' = Mg\frac{R}{\left(R+\frac{3R}{2}\right)^2} = \frac{Mg\cdot 4}{25}$

Change in weight = $Mg\frac{4}{25} - \frac{Mg}{9} = 49\,\text{N}$

40. The potential energy of a particle moving along x-direction varies as $V = \frac{Ax^2}{\sqrt{x}+B}$. The dimensions of $\frac{A^2}{B}$ are:

(1) $\left[M^{3/2} L^{1/2} T^{-3}\right]$

(2) $\left[M^{1/2} L T^{-3}\right]$

(3) $\left[M^2 L^{1/2} T^{-4}\right]$

(4) $[ML^2T^{-4}]$

Answer (3)

Sol. $V = \frac{Ax^2}{\sqrt{x}+B}$

As per homogeneous rule $B = \sqrt{L}$

$ML^2T^{-2} = \frac{AL^2}{L^{1/2}}$

$A = ML^{1/2}T^{-2}$

$\frac{A^2}{B} = \frac{M^2LT^{-4}}{L^{1/2}} = M^2L^{1/2}T^{-4}$

41. The two-dimensional motion of a particle, described by $\vec{r} = \left(\hat{i} + 2\hat{j}\right) A\cos\omega t$ is a/an:

A. parabolic path

B. elliptical path

C. periodic motion

D. simple harmonic motion

Choose the correct answer from the options given below:

(1) B, C and D only

(2) A, B and C only

(3) A, C and D only

(4) C and D only

Answer (4)

Sol. $\vec{r} = \left(\hat{i} + 2\hat{j}\right) A\cos\omega t$

$x = A\cos\omega t$

$y = 2A\cos\omega t$

$y = 2x$

The path is straight line.

The motion is SHM and periodic as

$\frac{dr}{dt} = -\left(\hat{i} + 2\hat{j}\right)\omega A\sin\omega t$

$\frac{d^2r}{dt^2} = -\left(\hat{i} + 2\hat{j}\right)\omega^2 A\cos\omega t$

$\vec{a} = -\omega^2\vec{r}$

42.

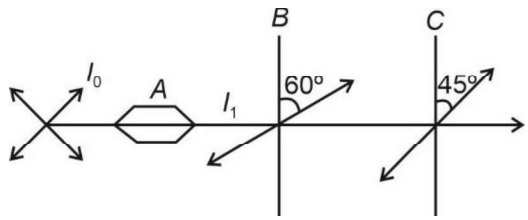

A beam of unpolarized light of intensity I_0 is passed through a polaroid A, then through another polaroid B, oriented at 60º and finally through another polaroid C, oriented at 45º relative to B as shown. The intensity of emergent light is:

(1) $\frac{I_0}{16}$

(2) $\frac{I_0}{4}$

(3) $\frac{I_0}{2}$

(4) $\frac{I_0}{32}$

Answer (1)

Sol. $I_1 = \frac{I_0}{2}$

$I_B = (I_1)\cos^2 60^\circ$

$= \frac{I_0}{2}\left(\frac{1}{2}\right)^2 = \frac{I_0}{8}$

$I_C = I_B \cos^2 45^\circ$

$= \frac{I_0}{8} \times \left(\frac{1}{\sqrt{2}}\right)^2 = \frac{I_0}{16}$

43. Select the correct statements among the following :

A. Slow neutrons can cause fission in $^{235}_{92}U$ than fast neutrons.

B. α-rays are Helium nuclei.

C. β-rays are fast moving electrons or positrons.

D. γ-rays are electromagnetic radiations of wavelengths larger than X-rays.

Choose the **most appropriate** answer from the options given below :

(1) A, B and C only

(2) A, B and D only

(3) A and B only

(4) C and D only

Answer (1)

Sol. (A) Slow neutron can cause fission in $^{235}_{92}U$ than fast neutrons because fast neutrons are too quick so they scatter of atoms instead of being captured by them

(B) α-rays are Helium nuclei, is a true statement

(C) β-rays are generated when neutron is converted into proton by releasing electron or proton is converted into neutron by releasing positron.

(D) γ-rays have higher energies as compared to X-rays. So they have smaller wavelength as compared to X-rays.

44. Let ω_1, ω_2 and ω_3 be the angular speed of the second hand, minute hand and hour hand of a smoothly running analog clock, respectively. If x_1, x_2 and x_3 are their respective angular distances in 1 minute then the factor which remains constant (k) is

(1) $\frac{\omega_1}{x_1} = \frac{\omega_2}{x_2} = \frac{\omega_3}{x_3} = k$

(2) $\omega_1 x_1 = \omega_2 x_2 = \omega_3 x_3 = k$

(3) $\omega_1 x_1^2 = \omega_2 x_2^2 = \omega_3 x_3^2 = k$

(4) $\omega_1^2 x_1 = \omega_2^2 x_2 = \omega_3^2 x_3 = k$

Answer (1)

Sol. $\omega_1 = \frac{2\pi}{60}$; $\quad x_1 = \frac{2\pi}{60} \times 60 = 2\pi$

$\omega_2 = \frac{2\pi}{3600}$; $\quad x_2 = \frac{2\pi}{3600} \times 60 = \frac{2\pi}{60}$

$\omega_3 = \frac{2\pi}{3600 \times 12}$; $\quad x_3 = \frac{2\pi}{3600 \times 12} \times 60 = \frac{2\pi}{720}$

$\frac{\omega_1}{x_1} = \frac{\omega_2}{x_2} = \frac{\omega_3}{x_3} = \frac{1}{60} = k$

45. The magnetic moment of an iron bar is M. It is now bent in such a way that it forms an arc section of a circle subtending an angle of 60° at the centre. The magnetic moment of this arc section is

(1) $\frac{3M}{\pi}$

(2) $\frac{4M}{\pi}$

(3) $\frac{M}{\pi}$

(4) $\frac{2M}{\pi}$

Answer (1)

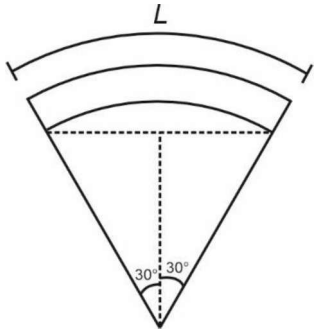

Sol. $M = m \cdot L$

$R\theta = L$

$$\frac{R\pi}{3} = L$$

$$R = \frac{3L}{\pi}$$

$$M' = m(2R)\sin 30°$$

$$= m(2)\frac{3L}{\pi} \times \frac{1}{2} = \frac{3}{\pi}mL = \frac{3M}{\pi}$$

46.

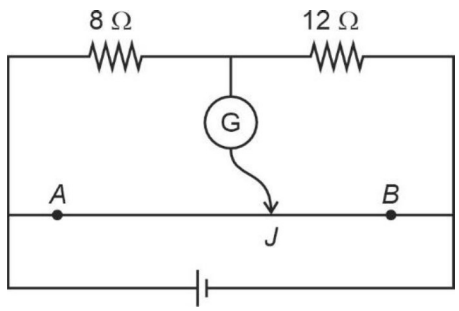

The given circuit shows a uniform straight wire *AB* of 40 cm length fixed at both ends. In order to get zero reading in the galvanometer *G*, the free end of *J* is to be placed from *B* at:

(1) 32 cm

(2) 8 cm

(3) 16 cm

(4) 24 cm

Answer (4)

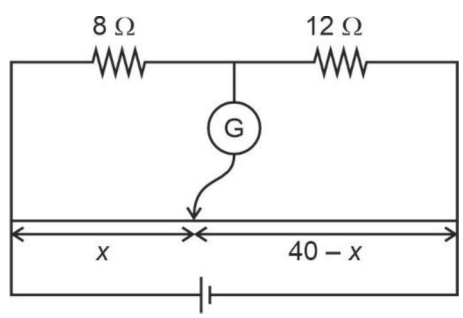

Sol. $\frac{8}{x} = \frac{12}{40 - x}$

$$\frac{2}{x} = \frac{3}{40 - x}$$

$80 - 2x = 3x$

$16 = x$

from B

$= 40 - 16 = 24$ cm

47. According to the law of equipartition of energy, the number of vibrational modes of a polyatomic gas of constant $\gamma = \frac{C_p}{C_v}$ is (C_P where C_V are the specific heat capacities of the gas at constant pressure and constant volume, respectively):

(1) $\frac{4+3\gamma}{\gamma-1}$

(2) $\frac{3+4\gamma}{\gamma-1}$

(3) $\frac{4-3\gamma}{\gamma-1}$

(4) $\frac{3-4\gamma}{\gamma-1}$

Answer (3)

Sol. A polygamic gas has 3 translational, 3 rotational and f vibration modes

$$U = \frac{3}{2}k_BT + \frac{3}{2}k_BT + f\,k_BT$$

$U = (3 + f)k_BT$

$C_V = (3 + f)R$

$C_p = (4 + f)R$

$$\frac{C_p}{C_v} = \frac{4+f}{3+f} = \gamma$$

$4 + f = 3\gamma + f\gamma$

$$4 - 3\gamma = f(\gamma - 1) \Rightarrow f = \frac{4-3\gamma}{\gamma-1}$$

48.

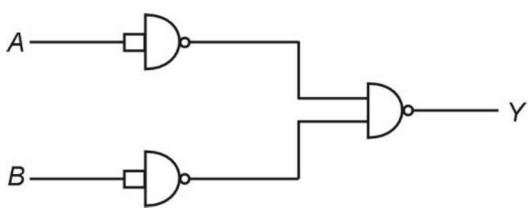

The output Y for the inputs A and B of the given logic circuit is :

(1) $A \cdot B$

(2) $\bar{A} \cdot \bar{B}$

(3) $A + B$

(4) $\bar{A} + \bar{B}$

Answer (3)

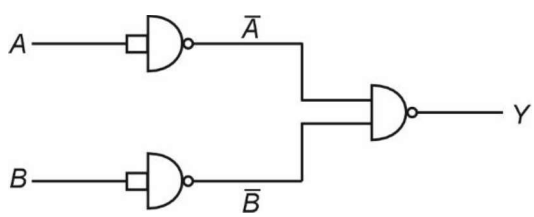

Sol.

$$Y = \overline{\bar{A}\bar{B}} = A + B$$

49. The amplitude of the charge oscillating in a circuit decreases exponentially as $Q = Q_0e^{-Rt/2L}$, where Q_0 is the charge at $t = 0$ s. The time at which charge amplitude decreases to 0.50 Q_0 is nearly:

[Given that $R = 1.5\ \Omega$, $L = 12$ mH, ln(2) = 0.693]

(1) 19.01 ms
(2) 11.09 ms
(3) 19.01 s
(4) 11.09 s

Answer (2)

Sol. Given $Q = Q_0e^{-Rt/2L}$

$R = 1.5\ \Omega$, $L = 12$ mH, ln(2) = 0.693

$Q = 0.5Q_0$, $t = ?$

$0.5Q_0 = Q_0e^{-Rt/2L}$

$$\Rightarrow \quad \frac{1}{2} = e^{-Rt/2L}$$

Taking log on both sides

$$\ln\left(\frac{1}{2}\right) = \ln e^{-Rt/2L}$$

$$\Rightarrow \ln 2 = \frac{Rt}{2L}$$

$$t = \frac{2L\ln 2}{R} = \frac{2\times 12\times 10^{-3}\times 0.693}{1.5}$$

$t = 11.09$ ms

50.

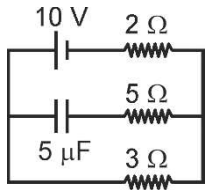

The steady state current in the circuit shown below is :

(1) 0.67 A
(2) 1.5 A
(3) 2 A
(4) 1 A

Answer (3)

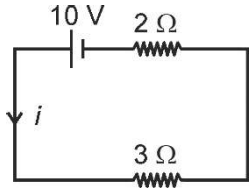

Sol. At steady state, capacitor will be completely charged and will not allow current to pass through it. The simplified circuit will be :

$$i = \frac{V}{R} \quad \Rightarrow \quad i = \frac{10}{2+3} = 2\text{ A}$$

CHEMISTRY

SECTION-A

51. The **correct** decreasing order of atomic radii (pm) of Li, Be, B and C is

(1) Be > Li > B > C

(2) Li > Be > B > C

(3) C > B > Be > Li

(4) Li > C > Be > B

Answer (2)

Sol. As the atomic number in a period increases, the effective nuclear charge also increases hence, atomic radii along the period decreases.

Correct order of atomic radii

Li > Be > B > C

52. Following data is for a reaction between reactants A and B :

Rate mol L^{-1} s^{-1}	[A]	[B]
2×10^{-3}	0.1 M	0.1 M
4×10^{-3}	0.2 M	0.1 M
1.6×10^{-2}	0.2 M	0.2 M

The order of the reaction with respect to A and B, respectively, are

(1) 1, 0

(2) 0, 1

(3) 1, 2

(4) 2, 1

Answer (3)

Sol. Let the rate equation is

$$\text{Rate} = k[A]^x[B]^y$$

Therefore, we can write

$$2 \times 10^{-3} = k[0.1]^x[0.1]^y \quad \ldots(i)$$

$$4 \times 10^{-3} = k[0.2]^x[0.1]^y \quad \ldots(ii)$$

$$1.6 \times 10^{-2} = k[0.2]^x[0.2]^y \quad \ldots(iii)$$

(ii) ÷ (i);

$$\frac{4 \times 10^{-3}}{2 \times 10^{-3}} = \frac{k[0.2]^x[0.1]^y}{k[0.1]^x[0.1]^y}$$

$$\Rightarrow \quad \frac{2}{1} = \frac{(0.2)^x}{(0.1)^x} = \left(\frac{2}{1}\right)^x$$

$$\therefore \quad x = 1$$

(ii) ÷ (iii);

$$\frac{4\times10^{-3}}{1.6\times10^{-2}} = \frac{k[0.2]^x[0.1]^y}{k[0.2]^x[0.2]^y}$$

$$\Rightarrow \quad \frac{1}{4} = \frac{(0.1)^y}{(0.2)^y} = \left(\frac{1}{2}\right)^y$$

$\therefore$ y = 2

$\therefore$ Rate = $k[A]^1[B]^2$

First order with respect to A while second order with respect to B.

53. Given below are two statements:

Statement I: Propene on treatment with diborane gives an addition product with the formula $((CH_3)_2-CH)_3B$.

Statement II: Oxidation of $((CH_3)_2-CH)_3B$ with hydrogen peroxide in presence of NaOH gives propan-2-ol.

In the light of the above statements, choose the **most appropriate** answer from the options given below:

(1) **Statement I** is correct but **Statement II** is incorrect

(2) **Statement I** is incorrect but **Statement II** is correct

(3) Both **Statement I** and **Statement II** are correct

(4) Both **Statement I** and **Statement II** are incorrect

Answer (2)

Sol.

$$CH_3CH=CH_2 + (H-BH_2)_2 \longrightarrow CH_3-CH_2-CH_2-BH_2 \xrightarrow{CH_3CH=CH_2} (CH_3-CH_2-CH_2)_2BH$$

$$\xrightarrow{CH_3CH=CH_2} (CH_3-CH_2-CH_2)_3B \xrightarrow{H_2O_2/\bar{O}H} \underset{\text{Propan-1-ol (Major)}}{CH_3-CH_2-CH_2-OH}$$

- $((CH_3)_2CH)_3B \xrightarrow{H_2O_2/\bar{O}H} CH_3-\underset{\underset{OH}{|}}{CH}-CH_3$

  Propan-2-ol

Statement I is incorrect but Statement II is correct.

54. Baeyer's reagent is :

(1) Acidic potassium permanganate solution

(2) Acidic potassium dichromate solution

(3) Cold, dilute, aqueous solution of potassium permanganate

(4) Hot, concentrated solution of potassium permanganate

Answer (3)

Sol. Baeyer's reagent is cold, dilute, aqueous solution of potassium permanganate

55. Which of the following molecules has "NON ZERO" dipole moment value?

(1) CCl_4 (2) HI

(3) CO_2 (4) BF_3

Answer (2)

Sol. Dipole moment of a molecule depends both on shape and bond dipole.

Molecule	**Shape**	**μ(Debye)**
CCl_4	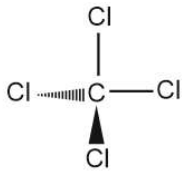	0
HI	H — I	0.38
CO_2	O = C = O	0
BF_3	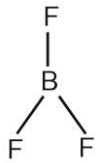	0

56.

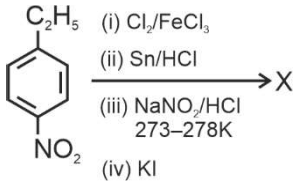

The major product X formed in the following reaction sequence is:

(1) 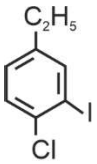

(2) 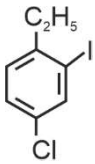

(3) 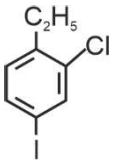

(4) 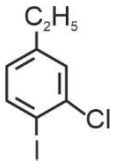

Answer (3)

Sol. 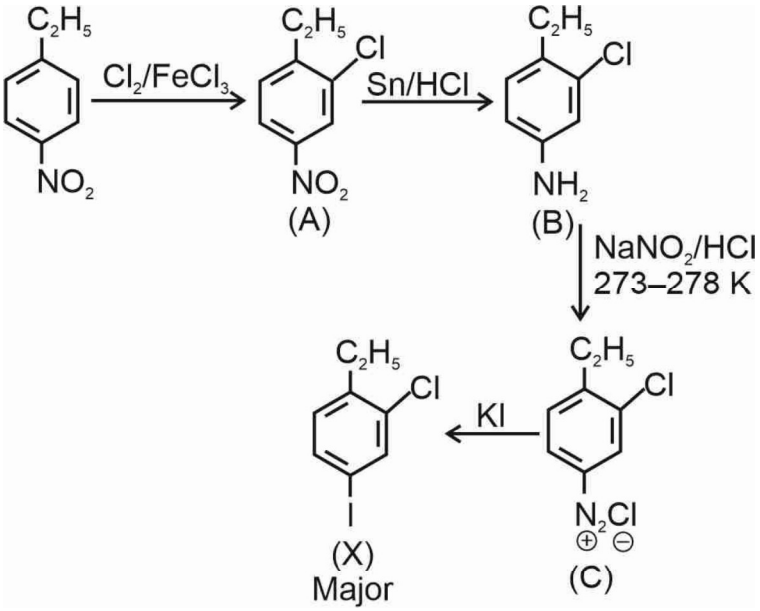

57. Which indicator is used in the titration of sodium hydroxide against oxalic acid and what is the colour change at the end point?

(1) Phenolphthalein, pink to yellow

(2) Alkaline $KMnO_4$, colourless to pink

(3) Phenolphthalein, colourless to pink

(4) Methyl orange, yellow to pinkish red colour

Answer (3)

Sol. For weak acid and strong base titration, phenolphthalein is used as indicator. In acidic medium phenolphthalein is colourless while in alkaline medium it is pink in colour.

58. Match List-I with List-II :

	List-I (Atom/Molecule)		**List-II (Property)**
A.	Nitrogen atom	I.	Paramagnetic
B.	Fluorine molecule	II.	Most reactive element in group 18
C.	Oxygen molecule	III.	Element with highest ionisation enthalpy in group 15
D.	Xenon atom	IV.	Strongest oxidising agent

Identify the **correct** answer from the options given below :

(1) A-III, B-I, C-IV, D-II

(2) A-I, B-IV, C-III, D-II

(3) A-II, B-IV, C-I, D-III

(4) A-III, B-IV, C-I, D-II

Answer (4)

Sol.

(Atom/Molecule)	**(Property)**
Nitrogen atom	Element with highest ionisation enthalpy in group 15
Fluorine molecule	Strongest oxidising agent
Oxygen molecule	Paramagnetic in nature
Xenon atom	Most reactive element in group 18

The correct match is A-III, B-IV, C-I, D-II

59. From the following select the one which is **not** an example of corrosion.

(1) Rusting of iron object

(2) Production of hydrogen by electrolysis of water

(3) Tarnishing of silver

(4) Development of green coating on copper and bronze ornaments

Answer (2)

Sol. Corrosion slowly coats the surfaces of metallic objects with oxides or other salts of the metal. The rusting of iron, tarnishing of silver, development of green coating on copper and bronze are some of the examples of corrosion.

- Production of H_2 by electrolysis of water is an example of electrolytic cell.

60. Which of the following pairs of ions will have same spin only magnetic moment values within the pair?

A. Zn^{2+}, Ti^{2+}

B. Cr^{2+}, Fe^{2+}

C. Ti^{3+}, Cu^{2+}

D. V^{2+}, Cu^{+}

Choose the **correct** answer from the options given below :

(1) C and D only (2) A and D only

(3) A and B only (4) B and C only

Answer (4)

Sol. Magnetic moment $\mu = \sqrt{n(n+2)}$ BM

$n \Rightarrow$ Number of unpaired electrons

Ion	n	μ(BM)
Zn^{2+}	0	0
Ti^{2+}	2	$\sqrt{8}$
Cr^{2+}	4	$\sqrt{24}$
Fe^{2+}	4	$\sqrt{24}$
Ti^{3+}	1	$\sqrt{3}$
Cu^{2+}	1	$\sqrt{3}$
V^{2+}	3	$\sqrt{15}$
Cu^{+}	0	0

Hence (Cr^{2+}, Fe^{2+}) and (Ti^{3+}, Cu^{2+}) are the pair of same magnetic moment.

61. At a given temperature and pressure, the equilibrium constant values for the equilibria are given below:

$3A_2 + B_2 \rightleftharpoons 2A_3B$, K_1

$A_3B \rightleftharpoons \frac{3}{2}A_2 + \frac{1}{2}B_2$, K_2

The relation between K_1 and K_2 is :

(1) $K_1^2 = 2K_2$ (2) $K_2 = \frac{K_1}{2}$

(3) $K_1 = \frac{1}{\sqrt{K_2}}$ (4) $K_2 = \frac{1}{\sqrt{K_1}}$

Answer (4)

Sol. $3A_2 + B_2 \rightleftharpoons 2A_3B$; K_1

$2A_3B \rightleftharpoons 3A_2 + B_2$; $K' = \frac{1}{K_1}$

$\frac{1}{2}A_3B \rightleftharpoons \frac{3}{2}A_2 + \frac{1}{2}B_2$; $K_2 = \sqrt{K'}$

$K_2 = \sqrt{K'}$

$= \frac{1}{\sqrt{K_1}}$

62. Arrange the following compounds in increasing order of their solubilities in chloroform:

NaCl, CH_3OH, cyclohexane, CH_3CN

(1) NaCl < CH_3CN < CH_3OH < Cyclohexane
(2) CH_3OH < CH_3CN < NaCl < Cyclohexane
(3) NaCl < CH_3OH < CH_3CN < Cyclohexane
(4) Cyclohexane < CH_3CN < CH_3OH < NaCl

Answer (1)

Sol. Since $CHCl_3$ is an organic solvent so, covalent (non-polar) compounds will be more soluble in it. As the dipole moment of solute increases, solubility in chloroform decreases. Hence increasing order of solubility.

NaCl < CH_3CN < CH_3OH < Cyclohexane

63. Identify the **incorrect** statement about PCl_5.

(1) PCl_5 possesses two different Cl – P – Cl bond angles
(2) All five P – Cl bonds are identical in length
(3) PCl_5 exhibits sp^3d hybridisation
(4) PCl_5 consists of five P – Cl (sigma) bonds

Answer (2)

Sol.

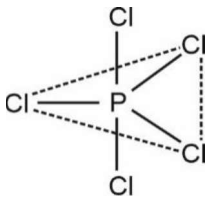

It is sp^3d hybridised with axial to equatorial angle of 90º and equatorial bond angles of 120º. It has five P – Cl sigma bonds.

Axial bonds are longer than equatorial bonds.

64. Choose the correct statement for the work done in the expansion and heat absorbed or released when 5 litres of an ideal gas at 10 atmospheric pressure isothermally expands into vacuum until volume is 15 litres :

(1) Both the heat and work done will be greater than zero
(2) Heat absorbed will be less than zero and work done will be positive
(3) Work done will be zero and heat will also be zero
(4) Work done will be greater than zero and heat will remain zero

Answer (3)

Sol. Since it is isothermal, $\Delta T = 0$

$\Delta U = nC_v\Delta T = 0$

Since expansion is taking place against vacuum

$P_{ext} = 0$

$W = -P_{ext}\Delta V = 0$

From first law of thermodynamics,

$\Delta U = q + W$

$0 = q + 0$

$q = 0$

65.

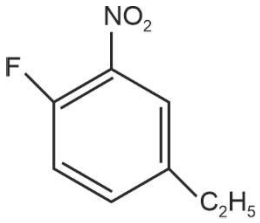

The correct IUPAC name of the compound

is:

(1) 4-ethyl-1-fluoro-2-nitrobenzene

(2) 4-ethyl-1-fluoro-6-nitrobenzene

(3) 3-ethyl-6-fluoro-1-nitrobenzene

(4) 1-ethyl-4-fluoro-3-nitrobenzene

Answer (1)

Sol.

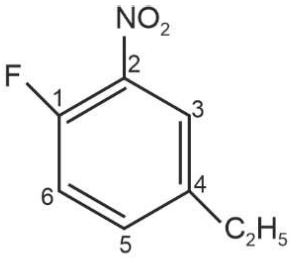

4-ethyl-1-fluoro-2-nitrobenzene

66. Which of the following set of ions act as oxidising agents?

(1) Ce^{4+} and Tb^{4+}

(2) La^{3+} and Lu^{3+}

(3) Eu^{2+} and Yb^{2+}

(4) Eu^{2+} and Tb^{4+}

Answer (1)

Sol. Most stable oxidation state of lanthanoids is +3

Ce^{4+} and Tb^{4+} will get reduced easily and will be good oxidising agents.

67. Select the **incorrect** reaction among the following:

(1) $CH_3COCl \xrightarrow[\Delta]{H_2O} CH_3COOH$

(2) 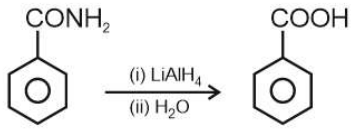

(3) $CH_3CH_2OH \xrightarrow[(ii)\ H_3O^{\oplus}]{(i)\ KMnO_4/OH^-} CH_3COOH$

(4) $CH_3CH_2CH_2OH \xrightarrow{CrO_3 - H_2SO_4} CH_3CH_2COOH$

Answer (2)

Sol. 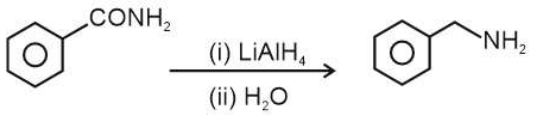

68. The UV-visible absorption bands in the spectra of lanthanoid ions are 'X', probably because of the excitation of electrons involving 'Y'. The 'X' and 'Y', respectively, are :

(1) Broad and f orbitals
(2) Narrow and f orbitals
(3) Broad and d and f orbitals
(4) Narrow and d and f orbitals

Answer (2)

Sol. In lanthanoids, absorption bands are narrow because of excitation within f-level.

69. Ethylene diaminetetraacetate ion is a/an:

(1) hexadentate ligand
(2) ambidentate ligand
(3) monodentate ligand
(4) bidentate ligand

Answer (1)

Sol. Ethylene diaminetetraacetate

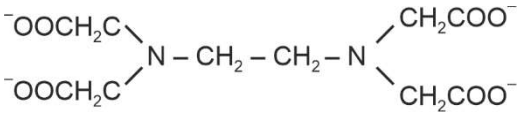

It is hexadentate as it can bind through two nitrogen and four oxygen atoms to a central metal ion.

70. The amount of glucose required to prepare 250 mL of $\frac{M}{20}$ aqueous solution is :

(Molar mass of glucose : 180 g mol^{-1})

(1) 2.25 g
(2) 4.5 g
(3) 0.44 g
(4) 1.125 g

Answer (1)

Sol. Molarity, $M = \frac{w_2 \times 1000}{M_2 \times (V)}$

w_2 = Amount of glucose

Given molarity $= \frac{M}{20}$

$\frac{1}{20} = \frac{w_2 \times 1000}{180 \times 250}$

$w_2 = \frac{180 \times 250}{20 \times 1000}$

= 2.25 g

71. Identify the **incorrect** statement from the following :

(1) The acidic strength of HX (X = F, Cl, Br and I) follows the order : HF > HCl > HBr > HI.

(2) Fluorine exhibits –1 oxidation state whereas other halogens exhibit +1, +3, +5 and +7 oxidation states also.

(3) The enthalpy of dissociation of F_2 is smaller than that of Cl_2.

(4) Fluorine is stronger oxidising agent than chlorine.

Answer (1)

Sol. The acidic strength of HX follows the order HF < HCl < HBr < HI

This is because bond enthalpy of hydrides of group 17 decreases down the group.

72. For the reaction in equilibrium

$N_2(g) + 3H_2(g) \rightleftharpoons 2NH_3(g), \Delta H = -Q$

Reaction is favoured in forward direction by:

(1) use of catalyst

(2) decreasing concentration of N_2

(3) low pressure, high temperature and high concentration of ammonia

(4) high pressure, low temperature and higher concentration of H_2

Answer (4)

Sol. $N_2(g) + 3H_2(g) \rightleftharpoons 2NH_3(g), \Delta H = -Q$

According to Le Chatelier's principle.

- Exothermic reactions are favoured at low temperature.
- Increase in pressure shifts the reaction in direction having lesser number of moles. Hence, the given reaction shifts forward on increasing pressure.
- Increasing the concentration of reactants shifts the reaction in forward direction. So high concentration of H_2 shifts reaction in forward direction.

73.

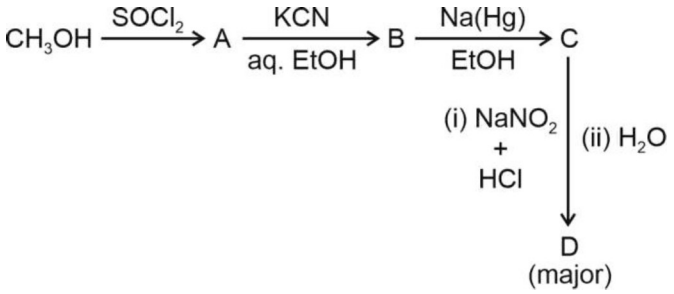

The major product D formed in the following reaction sequence is:

(1) 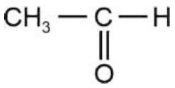

(2) 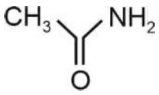

(3) CH_3CH_2OH

(4) CH_3CH_2Cl

Answer (3)

Sol.

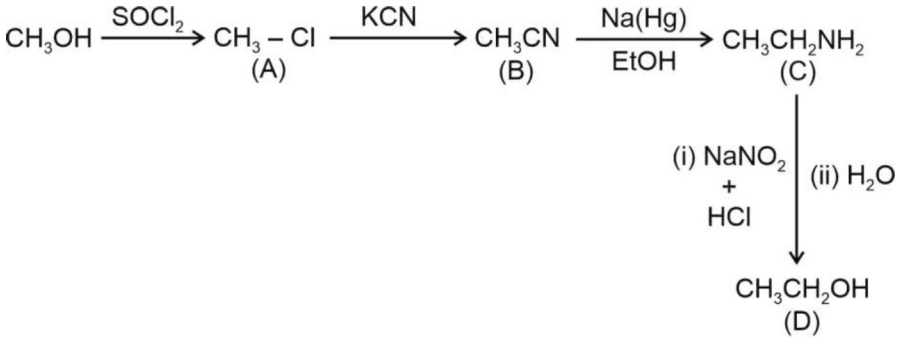

74. Match List-I with List-II:

	List-I (Block/group in periodic table)		**List-II (Element)**
A.	Lanthanoid	I.	Ce
B.	d-block element	II.	As
C.	p-block element	III.	Cs
D.	s-block element	IV.	Mn

Choose the **correct** answer from the options given below:

(1) A-I, B-II, C-IV, D-III

(2) A-I, B-IV, C-III, D-II

(3) A-I, B-IV, C-II, D-III

(4) A-IV, B-I, C-II, D-III

Answer (3)

Sol.

Element		**Block/group in periodic table**
Ce (Z = 58)	$\rightarrow$	Lanthanoid
As (Z = 33)	$\rightarrow$	p-block element
Cs (Z = 55)	$\rightarrow$	s-block element
Mn (Z = 25)	$\rightarrow$	d-block element

A-I, B-IV, C-II, D-III

75. Which of the following is **not** an ambidentate ligand?

(1) $C_2O_4^{2-}$ (2) SCN^-

(3) NO_2^- (4) CN^-

Answer (1)

Sol. Ambidentate ligands are those ligands which have two different donor atoms and either of two donor atom is attached to the metal during complex formation.

(1) 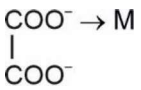 has only one donor site through 'O'. So, it is not ambidentate.

(2) $SCN \rightarrow M$

$NCS \rightarrow M$

(Ambidentate)

(3) 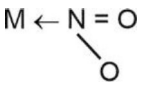

$M \leftarrow O-N=O$

(Ambidentate)

(4) $M \leftarrow CN$

$M \leftarrow NC$

(Ambidentate)

76. The quantum numbers of four electrons are given below :

I. $n = 4; l = 2; m_l = -2; s = -\frac{1}{2}$

II. $n = 3; l = 2; m_l = 1; s = +\frac{1}{2}$

III. $n = 4; l = 1; m_l = 0; s = +\frac{1}{2}$

IV. $n = 3; l = 1; m_l = -1; s = +\frac{1}{2}$

The **correct** decreasing order of energy of these electrons is

(1) IV > II > III > I (2) I > III > II > IV

(3) III > I > II > IV (4) I > II > III > IV

Answer (2)

Sol. (I) $n = 4, l = 2, m_l = -2, s = -\frac{1}{2}$; represents 4d (n + l = 6)

(II) $n = 3, l = 2, m_l = 1, s = +\frac{1}{2}$; represents 3d (n + l = 5)

(III) $n = 4, l = 1, m_l = 0, s = +\frac{1}{2}$; represents 4p (n + l = 5)

(IV) $n = 3, l = 1, m_l = -1, s = +\frac{1}{2}$; represents 3p (n + l = 4)

Order of energy depends on the (n + l), greater is the (n + l) value greater is the energy, if (n + l) is same, then it depends on n; if 'n' is more, energy is more.

Step-1 : According to (n + l)

Energy = (I) > (II) = (III) > (IV)

Step-2 : If n↑, then energy increases

Energy = (I) > (III) > (II) > (IV)

77. The major product C in the below mentioned reaction is:

$$CH_3CH_2CH_2Br \xrightarrow[\Delta]{\text{alc. KOH}} A \xrightarrow{HBr} B \xrightarrow[\Delta]{\text{aq. KOH}} C$$

(1) Propan-1-ol (2) Propan-2-ol

(3) Propane (4) Propyne

Answer (2)

Sol.

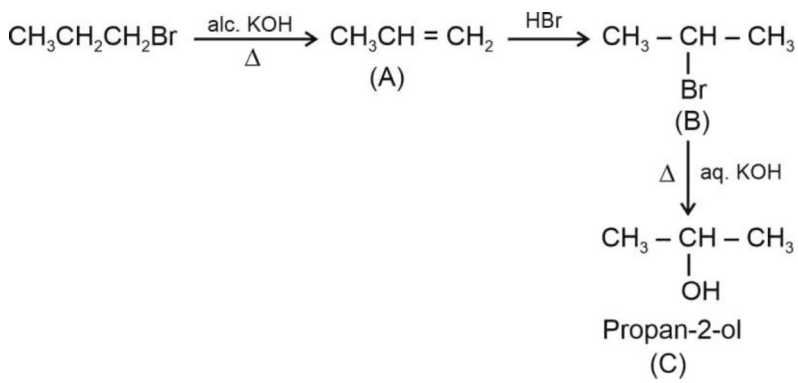

78. The compound that does not undergo Friedel-Crafts alkylation reaction but gives a positive carbylamine test is :

(1) Aniline (2) Pyridine

(3) N-methylaniline (4) Triethylamine

Answer (1)

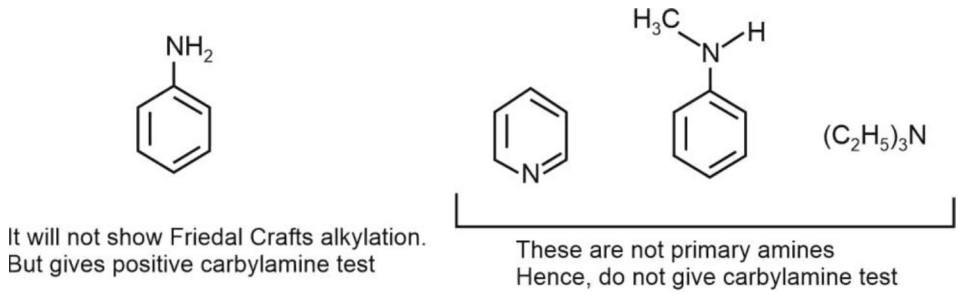

Sol. For positive carbylamine test, there must be the presence of primary amine.

79. For an endothermic reaction:

(A) q_p is negative.

(B) $\Delta_r H$ is positive.

(C) $\Delta_r H$ is negative.

(D) q_p is positive.

Choose the **correct** answer from the options given below:

(1) B and D
(2) C and D
(3) A and B
(4) A and C

Answer (1)

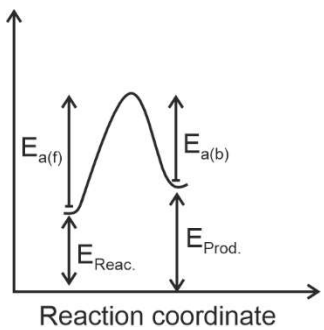

Sol. For endothermic reactions,

ΔH_r = positive (Heat is absorbed)

$\Delta H = E_{a(f)} - E_{a(b)}$

$\boxed{q_p = +ve}$

80. 1.0 g of H_2 has same number of molecules as in:

(1) 14 g of N_2
(2) 18 g of H_2O
(3) 16 g of CO
(4) 28 g of N_2

Answer (1)

Sol. Number of moles of $H_2 = \frac{1}{2} = 0.5$

Number of molecules of H_2 = 0.5 N_A.

(1) Number of moles of $N_2 = \frac{14}{28} = 0.5$

Number of molecules of N_2 = 0.5 N_A

(2) Number of moles of $H_2O = \frac{18}{18} = 1$

Number of molecules of H_2O = 1 × N_A = N_A

(3) Number of moles of $CO = \frac{16}{28} = \frac{4}{7}$

Number of molecules of CO = $\frac{4}{7}N_A$

(4) Number of moles of $N_2 = \frac{28}{28} = 1$

Number of molecules of N_2 = 1 × N_A = N_A

81. Which of the following plot represents the variation of ln k versus $\frac{1}{T}$ in accordance with Arrhenius equation?

(1) 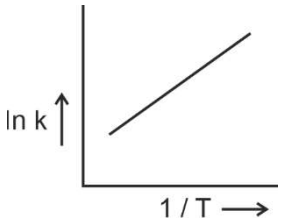

(2) 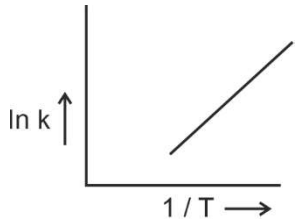

(3) 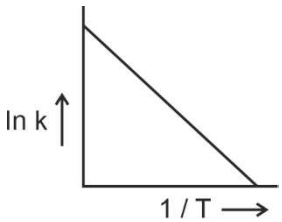

(4) 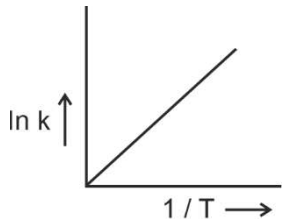

Answer (3)

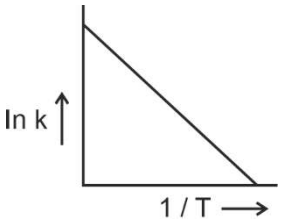

Sol. Using Arrhenius equation,

$$k = Ae^{-E_a/RT}$$

$$\ln k = \ln A - \frac{E_a}{RT}$$

$y = c + mx$, slope (m) = $-\frac{E_a}{R}$

Intercept = ln A

82. A steam volatile organic compound which is immiscible with water has a boiling point of 250°C. During steam distillation, a mixture of this organic compound and water will boil :

(1) above 100°C but below 250°C
(2) above 250°C
(3) at 250°C
(4) close to but below 100°C

Answer (4)

Sol. If one of the substances in the mixture is water and the other, a water insoluble substance, then the mixture will boil close to but below, 373 K (100°C).

83. Given below are two statements :

Statement I : Glycogen is similar to amylose in its structure.

Statement II : Glycogen is found in yeast and fungi also.

In the light of the above statements, choose the **correct** answer from the options given below :

(1) **Statement I** is true but **Statement II** is false.
(2) **Statement I** is false but **Statement II** is true.
(3) Both **Statement I** and **Statement II** are true.
(4) Both **Statement I** and **Statement II** are false.

Answer (2)

Sol. Glycogen is similar to amylopectin in its structure. Glycogen is also found in yeast and fungi.

So statement I is false but statement II is true.

84. The oxidation states **not** shown by Mn in given reaction is :

$$3MnO_4^{2-} + 4H^+ \longrightarrow 2MnO_4^- + MnO_2 + 2H_2O$$

A. +6

B. +2

C. +4

D. +7

E. +3

Choose the **most appropriate** answer from the options given below :

(1) D and E only

(2) B and D only

(3) A and B only

(4) B and E only

Answer (4)

Sol. In the following reaction

$$3MnO_4^{2-} + 4H^+ \longrightarrow 2MnO_4^- + MnO_2 + 2H_2O$$

Oxidation state of Mn	Species
+6	MnO_4^{2-}
+7	MnO_4^-
+4	MnO_2

So +2 and +3 oxidation state is not shown by Mn.

85. Given below are two statements:

Statement I: The Balmer spectral line for H atom with lowest energy is located at $\frac{5}{36}R_H$ cm^{-1}.

(R_H = Rydberg constant)

Statement II: When the temperature of blackbody increases, the maxima of the curve (intensity and wavelength) shifts to shorter wavelength.

In the light of the above statements, choose the **correct** answer from the options given below:

(1) **Statement I** is true but **Statement II** is false

(2) **Statement I** is false but **Statement II** is true

(3) Both **Statement I** and **Statement II** are true

(4) Both **Statement I** and **Statement II** are false

Answer (3)

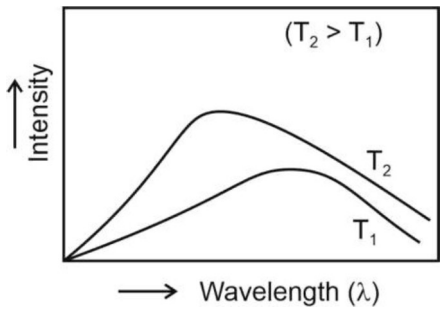

Sol. For Balmer series $n_1 = 2$

$n_2 = 3$

$$\bar{\nu} = \frac{1}{\lambda} = R_H\left[\frac{1}{n_1^2} - \frac{1}{n_2^2}\right]$$

$$\bar{\nu} = R_H\left[\frac{1}{4} - \frac{1}{9}\right]$$

$$\bar{\nu} = \frac{5R_H}{36}\ cm^{-1}$$

SECTION-B

86.

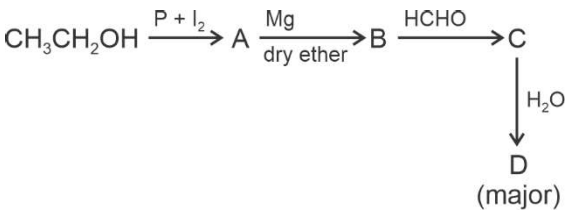

Identify D in the following sequence of reactions:

(1) n-propyl alcohol
(2) isopropyl alcohol
(3) propanal
(4) propionic acid

Answer (1)

Sol.

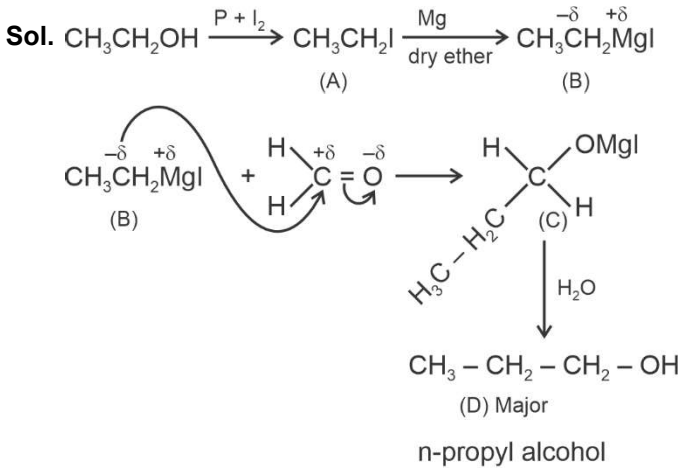

87. Identify the **incorrect** statement.

(1) PEt_3 and $AsPh_3$ as ligands can form $d\pi$-$d\pi$ bond with transition metals

(2) The N – N single bond is as strong as the P – P single bond

(3) Nitrogen has unique ability to form $p\pi$-$p\pi$ multiple bonds with nitrogen, carbon and oxygen

(4) Nitrogen cannot form $d\pi$-$p\pi$ bond as other heavier elements of its group

Answer (2)

Sol.
- PEt_3 and $AsPh_3$ as ligands can form $d\pi$-$d\pi$ bond with transition metals.
- The N – N single bond is weaker than the single P – P bond because of high inter-electronic repulsion of the non-bonding electrons.
- Nitrogen has unique ability to form $p\pi$-$p\pi$ multiple bonds with itself, carbon and oxygen.
- Nitrogen cannot form $d\pi$-$p\pi$ bond as other heavier elements of its group.

88. Match **List-I** with **List-II** :

	List-I (Test/reagent)		**List-II (Radical identified)**
A.	Lake Test	I.	NO_3^-
B.	Nessler's Reagent	II.	Fe^{3+}
C.	Potassium sulphocyanide	III.	Al^{3+}
D.	Brown Ring Test	IV.	NH_4^+

Choose the **correct** answer from the options given below :

(1) A-IV, B-II, C-III, D-I

(2) A-II, B-IV, C-III, D-I

(3) A-II, B-III, C-IV, D-I

(4) A-III, B-IV, C-II, D-I

Answer (4)

Sol. Lake test – Al^{3+}

Nessler's reagent – NH_4^+

Potassium sulphocyanide – Fe^{3+}

Brown ring test – NO_3^-

89. Match List-I with List-II:

	List-I Molecule		**List-II Bond enthalpy (kJ mol^{-1})**
A.	HCl	I.	435.8
B.	N_2	II.	498
C.	H_2	III.	946.0
D.	O_2	IV.	431.0

Choose the correct answer from the options given below:

(1) A-III, B-IV, C-I, D-II

(2) A-IV, B-I, C-III, D-II

(3) A-IV, B-III, C-II, D-I

(4) A-IV, B-III, C-I, D-II

Answer (4)

Sol.

Molecule	Bond enthalpy (kJ mol^{-1})
HCl	431.0
N_2	946.0
H_2	435.8
O_2	498

90. The standard cell potential of the following cell $Zn|Zn^{2+}(aq)|Fe^{2+}(aq)|Fe$ is 0.32 V. Calculate the standard Gibbs energy change for the reaction :

$Zn(s) + Fe^{2+}(aq) \rightarrow Zn^{2+}(aq) + Fe(s)$

(Given : 1 F = 96487 C)

(1) –61.75 kJ mol^{-1}

(2) +5.006 kJ mol^{-1}

(3) –5.006 kJ mol^{-1}

(4) +61.75 kJ mol^{-1}

Answer (1)

Sol. $\Delta_r G^{\ominus} = -nF\,E^{\ominus}_{cell}$

For the given reaction, n = 2

$\therefore\ \Delta_r G^{\ominus} = -2 \times 96487 \times 0.32$

$= -61751.68$ J mol^{-1}

$= -61.751$ kJ mol^{-1}

91. Match List-I will List-II:

List-I	**List-II**
Solid salt treated with dil. H_2SO_4	**Anion detected**
A. effervescence of colourless gas	I. NO_2^-
B. gas with smell of rotten egg	II. CO_3^{2-}
C. gas with pungent smell	III. S^{2-}
D. brown fumes	IV. SO_3^{2-}

Choose the **correct** answer from the options given below:

(1) A-II, B-III, C-IV, D-I

(2) A-IV, B-III, C-II, D-I

(3) A-I, B-II, C-III, D-IV

(4) A-II, B-III, C-I, D-IV

Answer (1)

Sol.

	Anion	—	**Observation on treatment with dil. H_2SO_4**
(A)	Carbonate $\left(CO_3^{2-}\right)$		Brisk effervescence of colourless and odourless gas (CO_2)
(B)	Sulphide $\left(S^{2-}\right)$		Evolution of colourless gas with rotten egg like smell (H_2S)
(C)	Sulphite $\left(SO_3^{2-}\right)$		Gas with pungent smell (SO_2)
(D)	Nitrite $\left(NO_2^{-}\right)$		Brown fumes (NO_2)

Correct Match : A – II, B-III, C-IV, D-I

92. The ratio of solubility of AgCl in 0.1 M KCl solution to the solubility of AgCl in water is:
(Given : Solubility product of AgCl = 10^{-10})

(1) 10^{-4} (2) 10^{-6}
(3) 10^{-9} (4) 10^{-5}

Answer (1)

Sol.

Solubility of AgCl (in 0.1 M KCl)	Solubility of AgCl (in water)
$AgCl(aq) \rightleftharpoons \underset{s}{Ag^+}(aq) + \underset{(s+0.1)}{Cl}(aq^-)$ $K_{sp} = (s)(s + 0.1)$ $s << 0.1 \therefore (s+0.1) \approx 0.1$ M $\therefore 10^{-10} = s \times 0.1$ $\therefore s = \frac{10^{-10}}{0.1} = 10^{-9}$ M	$AgCl(aq) \rightleftharpoons \underset{s}{Ag^+}(aq) + \underset{s}{Cl^-}(aq)$ $K_{sp} = s^2$ $\therefore 10^{-10} = s^2$ $\therefore s = \sqrt{10^{-10}} = 10^{-5}$ M
Hence ratio of solubilities of AgCl = $10^{-9} : 10^{-5} = 10^{-4} : 1$	

93. On complete combustion, 0.3 g of an organic compound gave 0.2 g of CO_2 and 0.1 g of H_2O. The percentage composition of carbon and hydrogen in the compound, respectively is:

(1) 4.07% and 15.02% (2) 18.18% and 3.70%
(3) 15.02% and 4.07% (4) 3.70% and 18.18%

Answer (2)

Sol. Percentage of carbon $= \frac{12 \times m_2 \times 100}{44 \times m}$

m = mass of organic compound = 0.3 g

m_2 = mass of carbon dioxide = 0.2 g

$\therefore \% C = \frac{12 \times 0.2 \times 100}{44 \times 0.3} = 18.18\%$

Percentage of hydrogen $= \frac{2 \times m_1 \times 100}{18 \times m}$

m_1 = mass of water = 0.1 g

$\therefore \% H = \frac{2 \times 0.1 \times 100}{18 \times 0.3} = 3.70\%$

94.

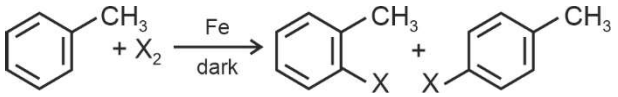

The following reaction method

is **not** suitable for the preparation of the corresponding haloarene products, due to high reactivity of halogen, when X is :

(1) F (2) I

(3) Cl (4) Br

Answer (1)

Sol.

- Aryl chlorides and bromides can easily be prepared by electrophilic substitution of arenes (toluene) with Cl_2 and Br_2 respectively in the presence of Lewis acid catalyst (Fe in dark).
- Reaction with I_2 is reversible and requires the presence of oxidising agent.
- Corresponding fluoroarene is not prepared by this method due to high reactivity of fluorine.

  Hence, 'X' is F.

95.

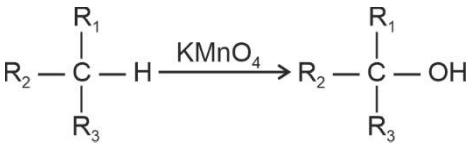

The alkane that can be oxidized to the corresponding alcohol by $KMnO_4$ as per the equation

is, when:

(1) $R_1 = H; R_2 = H; R_3 = H$ (2) $R_1 = CH_3; R_2 = CH_3; R_3 = CH_3$

(3) $R_1 = CH_3; R_2 = H; R_3 = H$ (4) $R_1 = CH_3; R_2 = CH_3; R_3 = H$

Answer (2)

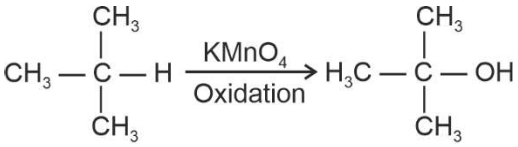

Sol. Generally alkanes resist oxidation but alkane with tertiary H atom(s) can be oxidised to corresponding alcohols by $KMnO_4$

$\therefore R_1 \Rightarrow CH_3 \quad R_2 \Rightarrow CH_3 \quad R_3 \Rightarrow CH_3$

96. For the following reaction at 300 K

$A_2(g) + 3B_2(g) \rightarrow 2AB_3(g)$

the enthalpy change is +15 kJ, then the internal energy change is :

(1) 19988.4 J

(2) 200 J

(3) 1999 J

(4) 1.9988 kJ

Answer (1)

Sol. $A_2(g) + 3B_2(g) \rightarrow 2AB_3(g)$

$\Delta n_{(g)} = n_{(P)} - n_{(R)}$

$= 2 - 3 - 1 = -2$

$\Delta H = \Delta U + \Delta n_g RT$

$15 \times 1000 = \Delta U - 2 \times 8.314 \times 300$

$\Delta U = 15000 + 600 \times 8.314$

$= 15000 + 6 \times 831.4$

$= 15000 + 4988.4$

$\Delta U = 19988.4$ J

97. Rate constants of a reaction at 500 K and 700 K are 0.04 s^{-1} and 0.14 s^{-1}, respectively; then, activation energy of the reaction is :

(Given: log3.5 = 0.5441, R = 8.31 J K^{-1} mol^{-1})

(1) 182310 J
(2) 18500 J
(3) 18219 J
(4) 18030 J

Answer (3)

Sol. $K = Ae^{-E_a/RT}$

After taking ln both side

$$\ln K = \ln A - \frac{E_a}{RT}$$

$$\ln K_1 = \ln A - \frac{E_a}{RT_1} \text{ at temp. } T_1 \quad \ldots(i)$$

$$\ln K_2 = \ln A - \frac{E_a}{RT_2} \text{ at temp. } T_2 \quad \ldots(ii)$$

(ii) – (i)

$$\ln K_2 - \ln K_1 = \frac{E_a}{R}\left[\frac{1}{T_1} - \frac{1}{T_2}\right]$$

$$\ln\frac{K_2}{K_1} = \frac{E_a}{R}\left[\frac{1}{500} - \frac{1}{700}\right]$$

$$\ln\frac{0.14}{0.04} = \frac{E_a}{R}\left[\frac{700-500}{500\times700}\right]$$

$$\ln\frac{14}{4} = \frac{E_a}{R}\left[\frac{200}{500\times700}\right]$$

$$\log 3.5 = \frac{E_a}{2.303\times R}\left[\frac{1}{250\times7}\right]$$

$$0.5441 = \frac{E_a}{2.303\times8.31}\left[\frac{1}{250\times7}\right]$$

$E_a = 0.5441 \times 8.31 \times 250 \times 7 \times 2.303$

$= 0.5441 \times 83.1 \times 25 \times 7 \times 2.303$

$= 18222.65$

≈ 18219 J

98. Mass of glucose ($C_6H_{12}O_6$) required to be dissolved to prepare one litre of its solution which is isotonic with 15 g L^{-1} solution of urea (NH_3CONH_2) is (Given: Molar mass in g mol^{-1} C : 12, H : 1, O : 16, N : 14)

(1) 55 g
(2) 15 g
(3) 30 g
(4) 45 g

Answer (4)

Sol. For isotonic solutions [osmotic pressure must be equal]

$\pi_1 = \pi_2$

$C_1RT = C_2RT$

$C_1 = C_2$

$\frac{m}{180 \times 1} = \frac{15}{60 \times 1}$ (m is the mass of glucose)

$m = \frac{180}{4} = 45$ g

99. $[Mn_2(CO)_{10}]$ and $[Co_2(CO)_8]$ structures have

A. Metal-Metal linkage
B. Terminal CO groups
C. Bridging CO groups
D. Metal in zero oxidation state

Choose the **correct** answer from the options given below

(1) Only A, B, C
(2) Only B, C, D
(3) Only A, C, D
(4) Only A, B, D

Answer (4)

Sol.

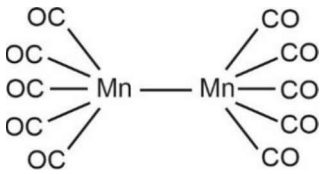

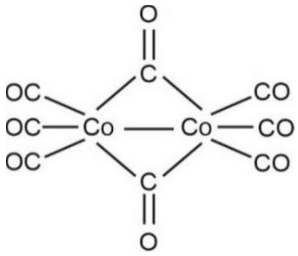

A. Metal-Metal linkage present.
B. Terminal CO groups are present
C. In $[Mn_2(CO)_{10}]$ bridging CO groups are not present.
D. Metal is in zero oxidation state.

100. Methyl group attached to a positively charged carbon atom stabilizes the carbocation due to

(1) –I inductive effect
(2) electromeric effect
(3) hyperconjugation
(4) mesomeric effect

Answer (3)

Sol.

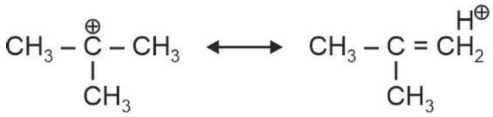

Methyl group attached to a positively charged carbon atom stabilizes the carbocation due to hyperconjugation and +I effect.

BOTANY

SECTION-A

101. The regions with high level of species richness, high degree of endemism and a loss of 70% of the species and habitat are identified as:

(1) Natural Reserves

(2) Sacred Groves

(3) Biodiversity Hotspots

(4) Biogeographical Regions

Answer (3)

Sol. The regions with high level of species richness, high degree of endemism and a loss of most of the species and habitat are identified as Biodiversity hotspots.

102. Which of the following simple tissues are commonly found in the fruit walls of nuts and pulp of pear?

(1) Sclereids

(2) Fibres

(3) Parenchyma

(4) Collenchyma

Answer (1)

Sol. Sclereids are commonly found in the hard parts of the plant such as fruit walls of nuts, or they occur in soft parts, *i.e.*, pulp of the fruits, like pear.

103. In a chromosome, there is a specific DNA sequence, responsible for initiating replication. It is called as:

(1) Recognition sequence

(2) Cloning site

(3) Restriction site

(4) *ori* site

Answer (4)

Sol. Option (4) is the correct answer because origin of replication (*ori*) is a sequence from where replication starts and any piece of DNA when linked to this sequence can be made to replicate, within the host cells.

Option (1) is incorrect because recognition sequence is a specific palindromic nucleotide sequence in DNA recognised by restriction endonuclease.

Options (2) and (3) are not the answers because cloning site/restriction site is the site on the vector for the use of restriction enzyme and it is similar to recognition site.

104. Given below are two statements:

Statement I: When many alleles of a single gene govern a character, it is called polygenic inheritance.

Statement II: In Polygenic inheritance, the effect of each allele is additive.

In the light of the above statements, choose the **correct** answer from the options given below.

(1) Statement I is true but Statement II is false

(2) Statement I is false but Statement II is true

(3) Both Statement I and Statement II are true

(4) Both Statement I and Statement II are false

Answer (2)

Sol. Polygenic inheritance refers to the inheritance of a trait governed by more than one gene.

In a polygenic trait the phenotype reflects the contribution of each allele *i.e.*, the effect of each allele is additive.

Hence, statement I is incorrect and statement II is correct.

105. Which of the following are required for the light reaction of Photosynthesis?

A. CO_2

B. O_2

C. H_2O

D. Chlorophyll

E. Light

Choose the **correct** answer from the options given below:

(1) A, C, D and E only

(2) C, D and E only

(3) A and B only

(4) A, C and E only

Answer (2)

Sol. For the process of light reaction, water, light and chlorophyll are required.

CO_2 is used during the second stage of photosynthesis *i.e.* dark reaction.

Oxygen is a product of light reaction formed by photolysis of water.

106. Match **List-I** with **List-II**:

	List-I		**List-II**
A.	Fleming	I.	Disc shaped sacs or cisternae near cell nucleus
B.	Robert Brown	II.	Chromatin
C.	George Palade	III.	Ribosomes
D.	Camillo Golgi	IV.	Nucleus

Choose the **correct** answer from the options given below:

(1) A-II, B-IV, C-III, D-I

(2) A-II, B-III, C-I, D-IV

(3) A-I, B-II, C-III, D-IV

(4) A-IV, B-II, C-III, D-I

Answer (1)

Sol. • Nucleus as a cell organelle was first described by Robert Brown as early as 1831.

- Later the material of the nucleus stained by the basic dyes was given the name chromatin by Flemming.
- Ribosomes are the granular structure first observed under the microscope as dense particle by George Palade.
- Camillo Golgi first observed densely stained reticular structure near the nucleus. It consist of many disc shaped sac or cisternae.

Hence, A-II, B-IV, C-III, D-I is correct.

107. Match **List-I** with **List-II**:

	List-I		**List-II**
	Type of Inheritance		**Example**
A.	Incomplete dominance	I.	Blood groups in human
B.	Co-dominance	II.	Flower colour in *Antirrhinum*
C.	Pleiotropy	III.	Skin colour in human
D.	Polygenic inheritance	IV.	Phenylketonuria

Choose the **correct** answer from the options given below:

(1) A-III, B-IV, C-II, D-I

(2) A-II, B-I, C-IV, D-III

(3) A-II, B-III, C-I, D-IV

(4) A-IV, B-I, C-III, D-II

Answer (2)

Sol. • Flower colour in *Antirrhinum* is a good example of incomplete dominance.

- Blood group in humans is an example of co-dominance where F_1 generation resembles both the parents.
- Phenylketonuria is an example of Pleiotropy.
- Skin colour in human shows polygenic inheritance.

Hence, A-II, B-I, C-IV, D-III is correct.

108. Which part of the ovule stores reserve food materials?

(1) Nucellus

(2) Integument

(3) Placenta

(4) Funicle

Answer (1)

Sol. Nucellus is a mass of cell enclosed within the integument and it has abundant food reserves.

Each ovule has one or more protective layer called integuments.

The ovule is a small structure attached to the placenta by means of a stalk called funicle.

109. Which one of the following is **not** found in Gymnosperms?

(1) Sieve cells

(2) Albuminous cells

(3) Tracheids

(4) Vessels

Answer (4)

Sol. Gymnosperm lack vessels in their xylem. In place of companion cells they have albuminous cells. They lack sieve tube but have sieve cells.

110. Which one of the following is **not** included under *in-situ* conservation?

(1) Wild-life sanctuary

(2) Botanical garden

(3) Biosphere reserve

(4) National park

Answer (2)

Sol. Botanical garden is an *ex-situ* conservation strategy of biodiversity.

Wild-life Sanctuary, Biosphere Reserve and National Parks are *in-situ* conservation strategy of biodiversity.

111. Given below are two statements:

Statement I : The Indian Government has set up GEAC, which will make decisions regarding the validity of GM research.

Statement II : Biopiracy is the term used to refer to the use of bio-resources by native people.

In the light of the above statements, choose the **correct** answer from the options given below :

(1) **Statement I** is true but **Statement II** is false

(2) **Statement I** is false but **Statement II** is true

(3) Both **Statement I** and **Statement II** are true

(4) Both **Statement I** and **Statement II** are false

Answer (1)

Sol. Option (1) is the correct answer because Indian Government has set up organisations such as GEAC (Genetic Engineering Approval Committee), which will make decisions regarding the validity of GM research and the safety of introducing GM-organisms for public services and Biopiracy is used to refer to the use of bioresources by multinational companies and other organisations without proper authorisation from the countries and people concerned without compensatory payment, thus statement I is true but statement II is false.

112. Pollen grains remain preserved as fossils due to the presence of :

(1) Epidermal layer

(2) Tapetum

(3) Exine layer

(4) Intine layer

Answer (3)

Sol. Pollen grains are well-preserved as fossils because of the presence of sporopollenin, which is found in the outer layer of pollen, *i.e.*, exine.

113. Identify the **incorrect** pair :

(1) Sphenopsida – *Adiantum*

(2) Pteropsida – *Dryopteris*

(3) Psilopsida – *Psilotum*

(4) Lycopsida – *Selaginella*

Answer (1)

Sol. *Equisetum* belongs to Sphenopsida.

Adiantum belongs to Pteropsida.

114. Which of the following is the **correct** match?

(1) Gymnosperms : *Cedrus, Pinus, Sequoia*

(2) Angiosperms : *Wolffia, Eucalyptus, Sequoia*

(3) Bryophytes : *Polytrichum, Polysiphonia, Sphagnum*

(4) Pteridophytes : *Equisetum, Ginkgo, Adiantum*

Answer (1)

Sol. Option (1) is correct as *Cedrus, Pinus* and *Sequoia* belongs to gymnosperms.

Option (2) is incorrect as *Sequoia* belongs to gymnosperms, not angiosperms.

Option (3) is incorrect as *Polysiphonia* belongs to rhodophyceae (algae) not bryophytes.

Option (4) is incorrect as *Ginkgo* belongs to gymnosperms, not pteridophytes.

115. Given below are two statements regarding RNA polymerase in prokaryotes.

Statement I : In prokaryotes, RNA polymerase is capable of catalysing the process of elongation during transcription.

Statement II : RNA polymerase associate transiently with 'Rho' factor to initiate transcription.

In the light of the above statements, choose the **correct** answer from the options given below :

(1) **Statement I** is true but **Statement II** is false

(2) **Statement I** is false but **Statement II** is true

(3) Both **Statement I** and **Statement II** are true

(4) Both **Statement I** and **Statement II** are false

Answer (1)

Sol. The RNA polymerase is only capable of catalysing the process of elongation, thus, statement I is correct.

RNA polymerase associates transiently with initiation-factor (σ) and termination-factor (ρ) to initiate and terminate the transcription. Thus, statement II is incorrect.

116. Which of the following is a nucleotide?

(1) Uridine

(2) Adenylic acid

(3) Guanine

(4) Guanosine

Answer (2)

Sol. Uridine is a nucleoside. Thus, option (1) is incorrect.

Adenylic acid is a nucleotide. Thus, option (2) is correct.

Guanine is a nitrogenous base. Thus, option (3) is incorrect.

Guanosine is a nucleoside. Thus, option (4) is incorrect.

117. Match **List-I** with **List-II** :

	List-I		**List-II**
A.	Vexillary aestivation	I.	Brinjal
B.	Epipetalous stamens	II.	Peach
C.	Epiphyllous stamens	III.	Pea
D.	Perigynous flower	IV.	Lily

Choose the **correct** answer from the options given below :

(1) A-III, B-I, C-IV, D-II

(2) A-III, B-IV, C-I, D-II

(3) A-III, B-II, C-I, D-IV

(4) A-II, B-I, C-IV, D-III

Answer (1)

Sol. In pea, vexillary aestivation is found.

Perigynous flowers are observed in peach.

Epiphyllous stamens are found in lily.

Epipetalous stamens are found in brinjal.

118. Match **List-I** with **List-II** :

	List-I		**List-II**
A.	China rose	I.	Free central
B.	Mustard	II.	Basal
C.	Primrose	III.	Axile
D.	Marigold	IV.	Parietal

Choose the **correct** answer from the options given below :

(1) A-IV, B-III, C-II, D-I

(2) A-II, B-III, C-IV, D-I

(3) A-III, B-IV, C-I, D-II

(4) A-III, B-IV, C-II, D-I

Answer (3)

Sol. China rose exhibits axile placentation.

Mustard exhibits parietal placentation.

Primrose exhibits free central placentation.

Marigold exhibits basal placentation.

119. Which of the following helps in maintenance of the pressure gradient in sieve tubes?

(1) Albuminous cells

(2) Sieve cells

(3) Phloem parenchyma

(4) Companion cells

Answer (4)

Sol. The companion cells help in maintaining the pressure gradient in the sieve tubes.

120. Mesosome in a cell is a :

(1) Membrane bound vesicular structure

(2) Chain of many ribosomes attached to a single mRNA

(3) Special structure formed by extension of plasma membrane

(4) Medium sized chromosome

Answer (3)

Sol. Mesosomes are formed by the extensions of plasma membrane into the cell. Thus, option (3) is correct.

Lysosomes are membrane bound vesicular structures. Thus, option (1) is incorrect.

Several ribosomes may attach to a single mRNA and form a chain called polyribosomes. Thus, option (2) is incorrect.

121. Match **List-I** with **List-II** :

	List-I		**List-II**
A.	Abscisic acid	I.	Promotes female flowers in cucumber
B.	Ethylene	II.	Helps seeds to withstand desiccation
C.	Gibberellin	III.	Helps in nutrient mobilisation
D.	Cytokinin	IV.	Promotes bolting in beet, cabbage etc

Choose the **correct** answer from the options given below:

(1) A-II, B-III, C-IV, D-I

(2) A-III, B-II, C-I, D-IV

(3) A-II, B-I, C-IV, D-III

(4) A-II, B-I, C-III, D-IV

Answer (3)

Sol. Abscisic acid $\rightarrow$ Helps seeds to withstand desiccation

Ethylene $\rightarrow$ Promotes female flowers in cucumber

Gibberellin $\rightarrow$ Promotes bolting in beet, cabbage etc.

Cytokinin $\rightarrow$ Helps in nutrient mobilisation

Hence, the correct answer is option (3)

122. Match **List-I** with **List-II** :

	List-I		**List-II**
A.	Genetically engineered Human Insulin	I.	Gene therapy
B.	GM Cotton	II.	*E. coli*
C.	ADA Deficiency	III.	Antigen-antibody interaction
D.	ELISA	IV.	*Bacillus thuringiensis*

Choose the **correct** answer from the options given below:

(1) A-III, B-II, C-IV, D-I

(2) A-II, B-I, C-IV, D-III

(3) A-IV, B-III, C-I, D-II

(4) A-II, B-IV, C-I, D-III

Answer (4)

Sol. In genetically engineered human insulin, *E. coli* is used as host cell.

⇒ For creating GM cotton, bacteria *Bacillus thuringiensis* is used.

⇒ Gene therapy is one of the treatment for ADA deficiency.

⇒ ELISA test is based on antigen-antibody interaction.

123. Match **List-I** with **List-II**:

	List-I		**List-II**
A.	ETS Complex I	I.	NADH Dehydrogenase
B.	ETS Complex II	II.	Cytochrome bC_1
C.	ETS Complex III	III.	Cytochrome C oxidase
D.	ETS Complex IV	IV.	Succinate Dehydrogenase

Choose the **correct** answer from the options given below :

(1) A-IV, B-I, C-III, D-II

(2) A-I, B-IV, C-II, D-III

(3) A-III, B-I, C-IV, D-II

(4) A-I, B-II, C-IV, D-III

Answer (2)

Sol. ETS complex I → NADH dehydrogenase

ETS complex II → Succinate dehydrogenase

ETS complex III → Cytochrome bC_1 complex

ETS complex IV → Cytochrome C oxidase complex

Hence the correct answer is option (2)

124. Cryopreservation technique is used for :

(1) Protection of environment

(2) Protection of Biodiversity hotspots

(3) Preservation of gametes in viable and fertile condition for a long period

(4) *In-situ* conservation

Answer (3)

Sol. Cryopreservation technique is a type of *ex-situ* conservation in which gametes of threatened species can be preserved in viable and fertile conditions for long period.

Hence the correct answer is option (3).

125. Which of the following are **correct** about cellular respiration?

A. Cellular respiration is the breaking of C-C bonds of complex organic molecules by oxidation.

B. The entire cellular respiration takes place in Mitochondria.

C. Fermentation takes place under anaerobic condition in germinating seeds.

D. The fate of pyruvate formed during glycolysis depends on the type of organism also.

E. Water is formed during respiration as a result of O_2 accepting electrons and getting reduced.

Choose the **correct** answer from the options given below:

(1) A, C, D, E only

(2) A, B, E only

(3) A, B, C, E only

(4) B, C, D, E only

Answer (1)

Sol. The entire cellular respiration do not take place in mitochondria. The process of glycolysis during respiration occur in cytoplasm of cell.

Hence statement A, C, D and E are correct.

126. Given below are two statements:

Statement I: In eukaryotes there are three RNA polymerases in the nucleus in addition to the RNA polymerase found in the organelles.

Statement II: All the three RNA polymerases in eukaryotic nucleus have different roles.

In the light of the above statements, choose the **correct** answer from the options given below:

(1) **Statement I** is correct but **Statement II** is incorrect

(2) **Statement I** is incorrect but **Statement II** is correct

(3) Both **Statement I** and **Statement II** are correct

(4) Both **Statement I** and **Statement II** are incorrect

Answer (3)

Sol. In eukaryotes, there are at least three RNA polymerase in the nucleus (in addition to the RNA polymerase found in the organelles). There is clear cut division of labour. RNA polymerase I transcribes rRNAs (28S, 18S, and 5.8S), whereas the RNA polymerase III is responsible for transcription of tRNA, 5 SrRNA and SnRNAs. The RNA polymerase II transcribes precursor of mRNA.

Hence statement I and statement II, both are correct.

127. Match **List-I** with **List-II**:

	List-I		**List-II**
A.	Histones	I.	Loosely packed chromatin
B.	Nucleosome	II.	Densely packed Chromatin
C.	Euchromatin	III.	Positively charged basic proteins
D.	Heterochromatin	IV.	DNA wrapped around histone octamer

Choose the **correct** answer from the options given below:

(1) A-IV, B-III, C-II, D-I

(2) A-III, B-I, C-IV, D-II

(3) A-II, B-III, C-IV, D-I

(4) A-III, B-IV, C-I, D-II

Answer (4)

Sol. Histones → Positively charged basic proteins

Nucleosome → DNA wrapped around histone octamer

Euchromatin → Loosely packed chromatin

Heterochromatin → Densely packed chromatin

Hence the correct answer is option (4).

128. Given below are two statements:

Statement I: Failure of segregation of chromatids during cell cycle resulting in the gain or loss of whole set of chromosome in an organism is known as aneuploidy.

Statement II: Failure of cytokinesis after anaphase stage of cell division results in the gain or loss of a chromosome is called polyploidy.

In the light of the above statements, choose the **correct** answer from the options given below:

(1) **Statement I** is true but **Statement II** is false

(2) **Statement I** is false but **Statement II** is true

(3) Both **Statement I** and **Statement II** are true

(4) Both **Statement I** and **Statement II** are false

Answer (4)

Sol. Failure of segregation of chromatids during cell division cycle results in the gain or loss of a chromosome(s), called aneuploidy.

Failure of cytokinesis after telophase of cell division results in an increase in a whole set of chromosomes in an organism and this phenomenon is known as polyploidy.

Hence the correct answer is option (4).

129. Recombination between homologous chromosomes is completed by the end of

(1) Diakinesis

(2) Zygotene

(3) Diplotene

(4) Pachytene

Answer (4)

Sol. Recombination between homologous chromosomes is completed by the end of pachytene.

130. Match **List-I** with **List-II**:

	List-I		**List-II**
A.	Metacentric chromosome	I.	Chromosome has a terminal centromere
B.	Sub-metacentric chromosome	II.	Middle centromere forming two equal arms of chromosome
C.	Acrocentric chromosome	III.	Centromere is slightly away from the middle of chromosome resulting into two unequal arms
D.	Telocentric chromosome	IV.	Centromere is situated close to its end forming one extremely short and one very long arm

Choose the **correct** answer from the options given below:

(1) A-II, B-I, C-IV, D-III

(2) A-IV, B-I, C-II, D-III

(3) A-I, B-II, C-III, D-IV

(4) A-II, B-III, C-IV, D-I

Answer (4)

Sol. Metacentric chromosomes → Middle centromere forming two equal arms of chromosomes

Sub-metacentric chromosomes → Centromere is slightly away from the middle of chromosomes resulting into two unequal arms.

Acrocentric chromosomes → Centromere is situated close to its end forming one extremely short and one very long arm.

Telocentric chromosomes → Chromosome has a terminal centromere

Hence the correct answer is option (4).

131. Ligases is a class of enzymes responsible for catalysing the linking together of two compounds.

Which of the following bonds is not catalysed by it?

(1) C – C

(2) P – O

(3) C – O

(4) C – N

Answer (1)

Sol. Option (1) is the correct answer because, ligases are the enzymes that catalyse the linking together of 2 compounds, *e.g.*, enzymes which catalyse joining of C – O, C – S, C – N, P – O *etc.* bonds.

⇒ Options (2), (3) and (4) are wrong as ligase catalyse the joining of P – O, C – O & C – N bonds.

132. F. Skoog observed that callus proliferated from the internodal segments of tobacco stem when auxin was supplied with one of the following except :

(1) Extract of Vascular tissues

(2) Coconut milk

(3) Abscisic acid

(4) Yeast Extract

Answer (3)

Sol. F. Skoog observed that from the internodal segments of tobacco stems the callus proliferated only if in addition to auxins the nutrient medium was supplied with the extracts of vascular tissues, yeast extract, coconut milk or DNA. Miller et al. later identified and crystallised the cytokinesis promoting active substance that they termed kinetin.

133. Given below are some statements about plant growth regulators.

A. All GAs are acidic in nature.

B. Auxins are antagonists to GAs.

C. Zeatin was isolated from coconut milk.

D. Ethylene induces flowering in Mango.

E. Abscisic acid induces parthenocarpy.

Choose the correct set of statements from the options given below:

(1) A, C, D

(2) B, E

(3) A, B, C

(4) B, D, E

Answer (1)

Sol. Abscisic acid is antagonistic to Gibberellic acid.

Auxins induce parthenocarpy in certain fruits, such as, tomatoes.

134. Identify the **incorrect** statement related to gel electrophoresis.

(1) Separated DNA fragments can be directly seen under UV radiation

(2) Separated DNA can be extracted from gel piece

(3) Fragment of DNA moves toward anode

(4) Sieving effect of agarose gel helps in separation of DNA fragments

Answer (1)

Sol. Option (1) is the correct answer because separated DNA fragments can be visualised only after staining the DNA with a compound known as ethidium bromide followed by exposure to UV radiation. We cannot see pure DNA fragments in visible light and without staining.

⇒ The DNA fragments separate (resolve) according to their size through sieving effect provided by agarose gel.

⇒ DNA is a negatively charged molecule, hence it moves towards the positive electrode (anode).

135. Which of the following examples show monocarpellary, unilocular ovary with many ovules?

A. *Sesbania*

B. Brinjal

C. *Indigofera*

D. Tobacco

E. *Asparagus*

Choose the correct answer from the options given below :

(1) B and E only

(2) C, D and E only

(3) A, B and D only

(4) A and C only

Answer (4)

Sol. Monocarpellary, unilocular ovary with many ovules is the characteristic feature of the members of the family Fabaceae. *Sesbania* and *Indigofera* are the members of this family. Brinjal and tobacco belong to the family Solanaceae whereas *Asparagus* belongs to the family Liliaceae.

SECTION-B

136. Given below are two statements :

Statement I: In the *lac* operon, the z gene codes for beta-galactosidase which is primarily responsible for the hydrolysis of lactose into galactose and glucose.

Statement II: In addition to lactose, glucose or galactose can also induce *lac* operon.

In the light of the above statements, choose the **correct** answer from the options given below :

(1) **Statement I** is true but **Statement II** is false

(2) **Statement I** is false but **Statement II** is true

(3) Both **Statement I** and **Statement II** are true

(4) Both **Statement I** and **Statement II** are false

Answer (1)

Sol. In the *lac* operon the z- gene codes for β-galactosidase which is primarily responsible for the hydrolysis of lactose into its monomeric units, galactose and glucose.

Glucose and galactose cannot act as the inducers of *lac* operon. Rather, lactose or allolactose act as inducers of *lac* operon.

137.

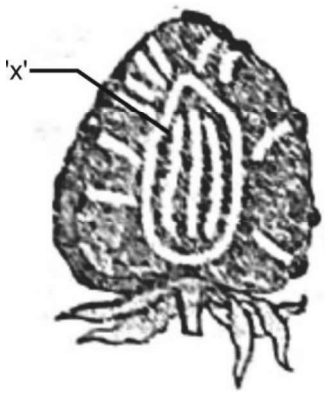

The part marked as 'x' in the given figure is

(1) Endosperm

(2) Thalamus

(3) Endocarp

(4) Mesocarp

Answer (2)

Sol. The given figure is of the false fruit, strawberry and 'x' represents the thalamus.

138. Given below are two statements:

Statement I: In a dicotyledonous leaf, the adaxial epidermis generally bears more stomata than the abaxial epidermis.

Statement II: In a dicotyledonous leaf, the adaxially placed palisade parenchyma is made up of elongated cells, which are arranged vertically and parallel to each other.

In the light of the above statements, choose the **correct** answer from the options given below:

(1) **Statement I** is true but **Statement II** is false

(2) **Statement I** is false but **Statement II** is true

(3) Both **Statement I** and **Statement II** are true

(4) Both **Statement I** and **Statement II** are false

Answer (2)

Sol. In a dicotyledonous leaf, adaxial epidermis (upper surface) generally bears very less stomata and may even lack stomata. It has less number of stomata in comparison to abaxial surface.

The adaxially placed palisade parenchyma is made up of elongated cells, arranged vertically and parallel to each other.

139. Which of the following are **not** fatty acids?

A. Glutamic acid

B. Arachidonic acid

C. Palmitic acid

D. Lecithin

E. Aspartic acid

Choose the **correct** answer from the options given below :

(1) C, D and E only

(2) A and B only

(3) A, D and E only

(4) B and C only

Answer (3)

Sol. Option (3) is the correct answer because glutamic acid and aspartic acid are amino acids while lecithin is a phospholipid. Palmitic acid and arachidonic acid are fatty acids.

140.

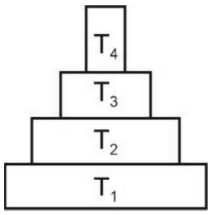

Consider the pyramid of energy of an ecosystem given below:

If T_4 is equivalent to 1000 J, what is the value at T_1?

(1) $\frac{10000}{10}$ J

(2) $\frac{10000}{10} \times 4$ J

(3) 10,000 J

(4) 10,00,000 J

Answer (4)

Sol. According to the given pyramid of energy, if T_4 is equivalent to 1000 J, then according to the 10 percent law, which states that only 10 percent of energy is transferred to each trophic level from the lower trophic level, the value at T_1 is 10,00,000 J.

T_1 = 10,00,000 J

$$T_2 = \frac{10}{100} \times 10,00,000 = 1,00,000 \text{ J}$$

$$T_3 = \frac{10}{100} \times 100000 = 10,000 \text{ J}$$

$$T_4 = \frac{10}{100} \times 10000 = 1000 \text{ J}$$

141. Which one of the following products diffuses out of the chloroplast during photosynthesis?

(1) ADP

(2) NADPH

(3) O_2

(4) ATP

Answer (3)

Sol. Product of light reaction are ATP, NADPH and O_2. Of these O_2 diffuses out of the chloroplast while ATP and NADPH are used to drive the processes leading to synthesis of food, more accurately, sugars.

142. Recombinant DNA molecule can be created normally by cutting the vector DNA and source DNA respectively with:

(1) Hind II, Hind II

(2) Hind II, Alu I

(3) Hind II, EcoR I

(4) Hind II, BamHI

Answer (1)

Sol. Option (1) is the correct answer because, unless we cut the vector and the source DNA with the same restriction enzyme, the recombinant vector molecule cannot be created.

In options (2), (3) and (4), restriction enzymes are different for cutting the vector DNA and source DNA, so they cannot be the answers.

143. Which one of the following is not a limitation of ecological pyramids?

(1) Saprophytes are not given any place in ecological pyramids

(2) It assumes a simple food chain, that almost never exists in nature

(3) It accommodates a food web

(4) It does not take into account the same species belonging to two or more trophic levels

Answer (3)

Sol. There are certain limitation of ecological pyramids.

Such as :

- It does not take into account the same species belonging to two or more trophic levels.
- It assumes a simple food chain, something that almost never exists in nature.
- It does not accommodate a food web.
- Saprophytes are not given any place in ecological pyramids even though they play a vital role in the ecosystem.

144. The *Bt* toxin in genetically engineered *Bt* cotton kills the pest by:

(1) Creating pores in the midgut

(2) Damaging the respiratory system

(3) Degenerating the nervous system

(4) Altering the pH of body fluids

Answer (1)

Sol. Option (1) is the correct answer because the activated toxin binds to the surface of midgut epithelial cells and creates pore that cause cell swelling and lysis and eventually cause death of the insect.

Bt toxin doesn't kill pest by affecting their respiratory system, nervous system and it doesn't alter the pH of body fluids. So, options (2), (3) and (4) are not the answer.

145. Match List-I with List-II:

	List-I		**List-II**
	Organisms		**Mode of Nutrition**
A.	Euglenoid	I.	Parasitic
B.	Dinoflagellate	II.	Saprophytic
C.	Slime mould	III.	Photosynthetic
D.	*Plasmodium*	IV.	Switching between photosynthetic and heterotrophic mode

Choose the **correct** answer from the options given below:

(1) A-III, B-IV, C-II, D-I

(2) A-IV, B-II, C-I, D-III

(3) A-IV, B-III, C-II, D-I

(4) A-IV, B-II, C-III, D-I

Answer (3)

Sol. Euglenoids are photosynthetic in the presence of sunlight, when deprived of sunlight they behave like heterotrophs.

Dinoflagellates are mostly marine and photosynthetic.

Slime moulds are saprophytic protists.

Plasmodium is malarial parasite which cause malaria.

146. Which of the following graphs depicts the effect of substrate concentration on velocity of enzyme catalysed reaction?

(1)
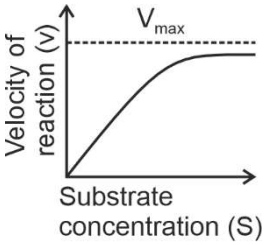

(2)
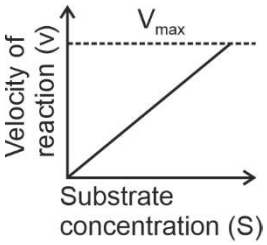

(3)
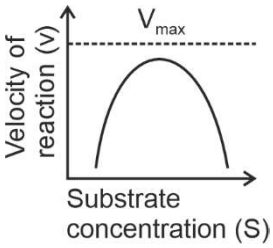

(4)
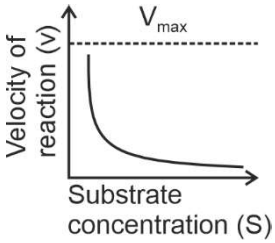

Answer (1)

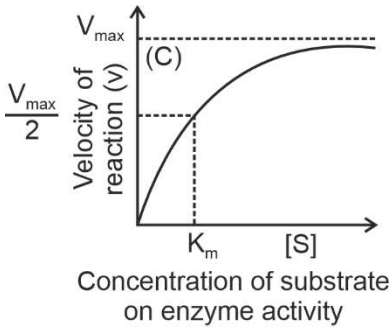

Sol. Option (1) is the correct answer because with the increase in substrate concentration, the velocity of enzymatic reaction rises at first. The reaction ultimately reaches maximum velocity (V_{max}) which is not exceeded by any further rise in concentration of the substrate. This is because the enzyme molecules are fewer than substrate molecules and after saturation of these molecules, there are no free enzyme molecules to bind the additional substrate molecules

Option (2) is incorrect as velocity of reaction is continuously increasing in the given graph.

In option (3) after reaching at V_{max}, velocity declines while in option (4) velocity of reaction declines from high on increasing substrate concentration. So, option (3) and (4) are incorrect.

147. When will the population density increase, under special conditions?

When the number of :

(1) Deaths exceeds number of births and also number of emigrants equals number of immigrants.

(2) Births plus number of immigrants equals number of deaths plus number of emigrants.

(3) Births plus number of emigrants is more than the number of deaths plus number of immigrants.

(4) Births plus number of immigrants is more than the sum of number of deaths and number of emigrants.

Answer (4)

Sol. (N) is the population density at time t, then its density at time t + 1 is

$N_{t+1} = N_t + [(B + I) - (D + E)]$

Population density will increase if the number of births plus the number of immigrants (B + I) is more than the number of deaths plus the number of emigrants (D + E).

148. When a tall pea plant with round seeds was selfed, it produced the progeny of :

(a) Tall plants with round seeds and

(b) Tall plants with wrinkled seeds.

Identify the genotype of the parent plant.

(1) TtRr

(2) TtRR

(3) TTRR

(4) TTRr

Answer (4)

Sol. As per the type of given progeny the genotype of the parent will be TTRr.

Selfing = $\overset{♀}{TTRr} \times \overset{♂}{TTRr}$

F_1 generation

♂/♀	TR	Tr
TR	TTRR	TTRr
Tr	TTRr	TTrr

According to the above cross progeny will be Tall round and Tall wrinkle.

149. Match **List-I** with **List-II**:

	List-I		List-II
A.	Biodiversity hotspot	I.	Khasi and Jantia hills in Meghalaya
B.	Sacred groves	II.	World Summit on Sustainable Development 2002
C.	Johannesburg, South Africa	III.	*Parthenium*
D.	Alien species invasion	IV.	Western Ghats

Choose the **correct** answer from the options given below:

(1) A-IV, B-I, C-II, D-III

(2) A-II, B-III, C-IV, D-I

(3) A-I, B-IV, C-III, D-II

(4) A-III, B-I, C-II, D-IV

Answer (1)

Sol. (1) Biodiversity hotspots are regions with very high levels of species richness and high degree of endemism.

Eg. Western Ghats, Sri Lanka, Indo-Burma and Himalaya

(2) In many cultures, tracts of forest were set aside, and all the trees and wildlife within were venerated and given total protection. Such sacred groves are found in Khasi and Jaintia, Hills in Meghalaya

(3) The world summit on sustainable development held in 2002 in Johannesburg, South Africa.

(4) *Parthenium* is an alien species

150.

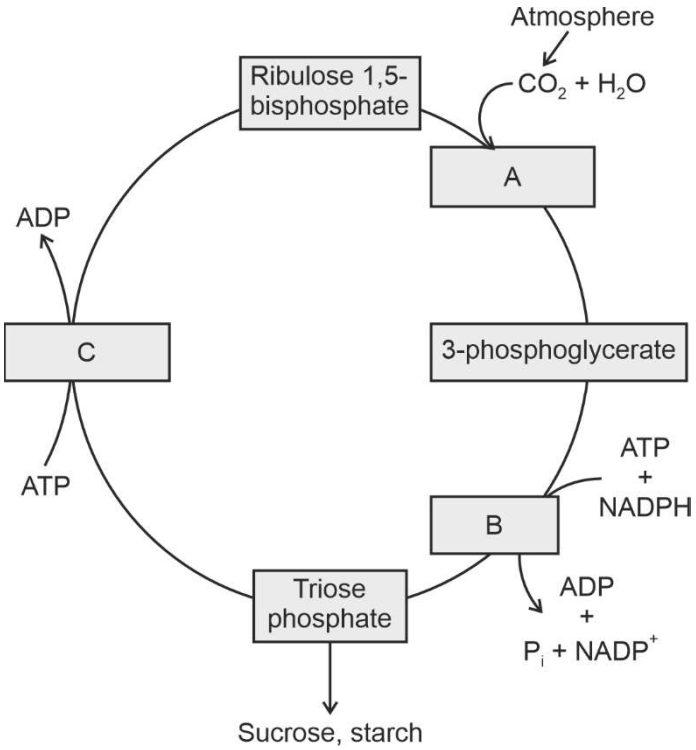

Observe the given figure. Identify the different stages labelled with alphabets by selecting the **correct** option.

(1) A-Carboxylation, B-Regeneration, C-Reduction

(2) A-Reduction, B-Decarboxylation, C-Regeneration

(3) A-Carboxylation, B-Reduction, C-Regeneration

(4) A-Reduction, B-Carboxylation, C-Regeneration

Answer (3)

Sol. The calvin cycle proceeds in three stages:

(A) Carboxylation, during which CO_2 combines with ribulose-1,5-bisphosphate.

(B) Reduction, during which carbohydrate is formed at the expense of the photochemically made ATP and NADPH.

(C) Regeneration during which the CO_2 acceptor ribulose-1,5-bisphosphate is formed again so that the cycle continues.

ZOOLOGY

SECTION-A

151. Match List-I with List-II:

	List I		List II
A.	Predator	I.	*Ophrys*
B.	Mutualism	II.	*Pisaster*
C.	Parasitism	III.	Female wasp and fig
D	Sexual deceit	IV.	Plasmodium

Chose the correct answer from the options given below:

(1) A-III, B-II, C-I, D-IV
(2) A-IV, B-I, C-II, D-III
(3) A-II, B-II, C-I, D-IV
(4) A-II, B-III, C-IV, D-I

Answer (4)

Sol.

(1) In predation one species is benefitted '+' while the other is detrimental '–'. *Pisaster* is an important predator in the rocky intertidal communities of the American pacific coast.

(2) In many species of fig trees, there is tight one-to-one relationship with the pollinator species of wasp. It means that a given fig species can be pollinated only by its 'partner' wasp species and no other species is an example of mutualism.

(3) *Plasmodium* is an endoparasite in humans that causes malaria.

(4) The Mediterranean orchid *Ophrys* employs 'sexual deceit' to get pollination done by a species of bee.

152. Match List-I with List-II:

	List I Location of Joint		List II Type of Joint
A.	Joint between humerus and pectoral girdle	I.	Gliding joint
B.	Knee joint	II.	Ball and Socket joint
C.	Joint between atlas and axis	III.	Hinge joint
D	Joint between carpals	IV.	Pivot joint

Chose the correct answer from the options given below:

(1) A-II, B-III, C-IV, D-I
(2) A-III, B-II, C-I, D-IV
(3) A-I, B-IV, C-III, D-II
(4) A-II, B-I, C-III, D-IV

Answer (1)

Sol. Option (1) is the correct answer because

	List I **Location of Joint**		**List II** **Type of Joint**
A.	Joint between humerus and pectoral girdle	II.	Ball and Socket joint
B.	Knee joint	III.	Hinge joint
C.	Joint between atlas and axis	IV.	Pivot joint
D	Joint between carpals	I.	Gliding joint

Thus, A-II, B-III, C-IV, D-I is the correct match.

153. Following are the steps involved in action of toxin in Bt. Cotton

A. The inactive toxin converted into active form due to alkaline pH of gut of insect.

B. *Bacillus thuringiensis* produce crystals with toxic insecticidal proteins.

C. The alkaline pH solubilises the crystals.

D. The activated toxin binds to the surface of midgut cells, creates pores and causes death of the insect.

E. The toxin proteins exist as inactive protoxins in bacteria.

Choose the correct sequence of steps from the options given below:

(1) $E \rightarrow C \rightarrow B \rightarrow A \rightarrow D$

(2) $B \rightarrow C \rightarrow A \rightarrow E \rightarrow D$

(3) $A \rightarrow E \rightarrow B \rightarrow D \rightarrow C$

(4) $B \rightarrow E \rightarrow C \rightarrow A \rightarrow D$

Answer (4)

Sol. Option (4) is the correct answer because the correct sequence of action of toxin in Bt. cotton is

B. *Bacillus thuringiensis* produces crystals with toxic insecticidal proteins.

E. The toxin proteins exist as inactive protoxins in bacteria.

C. The alkaline pH solubilises the crystals.

A. The inactive toxin converted into active form due to alkaline pH of gut of insect.

D. The activated toxin binds to the surface of midgut cells, creates pores and causes death of the insect.

Hence, $B \rightarrow E \rightarrow C \rightarrow A \rightarrow D$ is the correct order.

154. Match List-I with List-II:

	List I		**List II**
A.	Gene pool	I.	Stable within a generation
B.	Genetic drift	II.	Change in gene frequency by chance
C.	Gene flow	III.	Transfer of genes into or out of population
D	Gene frequency	IV.	Total number of genes and their alleles

Choose the correct answer from the options given below:

(1) A-III, B-II, C-I, D-IV

(2) A-IV, B-II, C-III, D-I

(3) A-I, B-II, C-III, D-IV

(4) A-II, B-III, C-IV, D-I

Answer (2)

Sol. The correct answer is option (2), because

	List I		List II
A.	Gene pool	IV.	Total number of genes and their alleles
B.	Genetic drift	II.	When change in gene frequency occurs by chance
C.	Gene flow	III.	When gene migration/transfer of genes into or out of population occurs multiple times.
D	Gene frequency	I.	According to Hardy Weinberg principle, gene frequency remains stable within generations.

Hence [A-IV, B-II, C-III, D-I] is the correct match.

155.

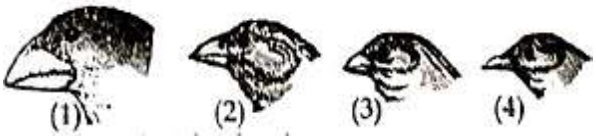

Which evolutionary phenomenon is depicted by the sketch given in figure?

(1) Artificial selection

(2) Genetic drift

(3) Convergent evolution

(4) Adaptive radiation

Answer (4)

Sol. The correct answer is option (4), because the evolutionary phenomenon depicted in the sketch is adaptive radiation as from the original seed-eating features, many other forms of finches with altered beaks arose, enabling them to become insectivorous and vegetarian finches.

Option (1) is incorrect because artificial selection is anthropogenic, where man breeds selected plants and animals for different uses.

Option (2) is incorrect because genetic drift is change in gene frequency by chance.

Option (3) is incorrect because convergent evolution is when different structures, with different origins evolve for the same function due to same habitat and hence have similarity. Darwin's finches are the example of divergent evolution.

156. A person with blood group ARh^- can receive the blood transfusion from which of the following types?

A. BRh^-

B. $ABRh^-$

C. ORh^-

D. ARh^-

E. ARh^+

Choose the correct answer from the options given below :

(1) D and E only

(2) D only

(3) A and B only

(4) C and D only

Answer (4)

Sol. The correct answer is option (4) because recipient is A blood group with Rh(–ve) antigen, hence cannot receive blood from any blood group with Rh(+ve) antigen and as A blood group individuals have anti-B antibodies in plasma. So, donor could be O (Rh –ve) and A (Rh –ve) only.

Options (1), (2) and (3) are not correct answers because B^-, AB^- and A^+ blood groups will lead to serve clumping reaction.

157. Enzymes that catalyse the removal of groups from substrates by mechanisms other than hydrolysis leaving double bonds, are known as :

(1) Transferases

(2) Oxidoreductases

(3) Dehydrogenases

(4) Lyases

Answer (4)

Sol. The correct answer is option (4) because lyases are group of enzymes that catalyse the removal of groups from substrates by mechanisms other than hydrolysis leaving double bonds.

Option (1) is incorrect because transferases are enzymes catalysing a transfer of a group G (other than hydrogen) between a pair of substrate S and S'.

Option (2) is incorrect because oxidoreductases are enzymes which catalyse oxidoreduction between two substrates S and S'.

Option (3) is incorrect because dehydrogenases are also known as oxidoreductases.

158. Match **List-I** with **List-II**.

	List-I **Event**		**List-II** **Stage of Prophase-I (Meiosis-I)**
A.	Chiasmata formation	I.	Pachytene
B.	Crossing over	II.	Diakinesis
C.	Synaptonemal complex formation	III.	Diplotene
D.	Terminalisation of chiasmata	IV.	Zygotene

Choose the correct answer from the options given below :

(1) A-III, B-I, C-IV, D-II

(2) A-II, B-I, C-III, D-IV

(3) A-III, B-I, C-II, D-IV

(4) A-II, B-III, C-IV, D-I

Answer (1)

Sol. Zygotene is the second stage of prophase I during this stage synaptonemal complex formation occur.

In pachytene the four chromatids of each bivalent chromosomes becomes distinct and clearly appears as tetrad and in this stage crossing over occurs.

Diplotene is recognised by the dissolution of the synaptonemal complex and the tendency of the recombined homologous chromosomes of the bivalents to separate from each other except at the sites of crossovers. These X-shaped are called chiasmata. Diakinesis is marked by terminalisation of chiasmata.

159. Match **List-I** with **List-II**.

	List-I		List-II
A.	Primary structure of protein	I.	Human haemoglobin
B.	Secondary structure of protein	II.	Disulphide bonds
C.	Tertiary structure of protein	III.	Polypeptide chain
D.	Quaternary structure of protein	IV.	Alpha helix and β sheet

Choose the correct answer from the options given below :

(1) A-III, B-IV, C-II, D-I
(2) A-III, B-II, C-I, D-IV
(3) A-I, B-III, C-II, D-IV
(4) A-IV, B-III, C-II, D-I

Answer (1)

Sol. The correct answer is option (1) because

	List-I		List-II
A.	Primary structure of protein	III.	Polypeptide chain with positional information of amino acids
B.	Secondary structure of protein	IV.	Alpha helix and β sheet structure
C.	Tertiary structure of protein	II.	Hollow woolen ball like structure with hydrogen and disulphide bonds
D.	Quaternary structure of protein	I.	Assembly of more than one polypeptides, seen in adult human haemoglobin

Hence, A-III, B-IV, C-II, D-I is the correct match.

160. Match **List-I** with **List-II**.

	List-I		List-II
A.	Epinephrine	I.	Hyperglycemia
B.	Thyroxine	II.	Smooth muscle contraction
C.	Oxytocin	III.	Basal metabolic rate
D.	Glucagon	IV.	Emergency hormone

Choose the correct answer from the options given below :

(1) A-II, B-I, C-IV, D-III
(2) A-III, B-II, C-I, D-IV
(3) A-IV, B-III, C-II, D-I
(4) A-I, B-IV, C-III, D-II

Answer (3)

Sol. The correct answer is option (3) because

- Epinephrine is an emergency hormone, also known as adrenaline and is secreted from adrenal medulla.
- Thyroxine is secreted from thyroid gland and plays an important role in regulation of basal metabolic rate.
- Oxytocin is a peptide hormone synthesised by hypothalamus and released by posterior pituitary. It causes smooth muscle contraction.
- Glucagon is secreted from α-cells of pancreas, acts mainly on hepatocytes and stimulates glycogenolysis resulting in an increased blood sugar level or hyperglycemia.

161. Which of the following statements is **correct** about the type of junction and their role in our body?

(1) Adhering junctions facilitate the cells to communicate with each other.

(2) Tight junctions help to stop substances from leaking across a tissue.

(3) Tight junctions help to perform cementing to keep neighbouring cells together.

(4) Gap junctions help to create gap between the cells and tissues.

Answer (2)

Sol. The correct answer is option (2), because tight junctions help to stop substances from leaking across a tissue.

Options (1), (3) and (4) are incorrect because

- Adhering junctions perform cementing to keep neighbouring cells together.
- Gap junctions facilitate the cells to communicate with each other by connecting the cytoplasm of adjoining cells for rapid transfer of ions, small molecules and sometimes big molecules.

162. Select the restriction endonuclease enzymes whose restriction sites are present for the tetracycline resistance (tet^R) gene in the pBR322 cloning vector.

(1) Bam HI and Sal I

(2) Sal I and Pst I

(3) Pst I and Pvu I

(4) Pvu I and Bam HI

Answer (1)

Sol. The correct answer is option (1), because the restriction sites for restriction endonucleases Bam HI and Sal I are present within the tet^R gene in the pBR322 cloning vector.

Options (2), (3) and (4) are incorrect because the restriction sites of *Pst* I and *Pvu* I are present within the amp^R gene in the pBR322 cloning vector.

163. Match List-I with List-II.

	List-I		**List-II**
A.	Chondrichthyes	I.	*Clarias*
B.	Cyclostomata	II.	*Carcharodon*
C.	Osteichthyes	III.	*Myxine*
D.	Amphibia	IV.	*Ichthyophis*

Choose the **correct** answer from the options given below:

(1) A-II, B-IV, C-I, D-III

(2) A-I, B-III C-II, D-IV

(3) A-II, B-III, C-I, D-IV

(4) A-I, B-II, C-III, D-IV

Answer (3)

Sol. The correct answer is option (3), because

- *Carcharodon* is a cartilaginous fish which belongs to the class Chondrichthyes.
- *Myxine* is a jawless vertebrate that belongs to the class Cyclostomata.
- *Clarias* is a bony fish which belongs to the class Osteichthyes.
- *Ichthyophis* is a limbless animal which belongs to the class Amphibia.

Hence the correct matches are

A. Chondrichthyes – *Carcharodon*

B. Cyclostomata – *Myxine*

C. Osteichthyes – *Clarias*

D. Amphibia – *Ichthyophis*

164. Given below are two statements: One is labelled as **Assertion A** and the other is labelled as **Reason R**.

Assertion A: During menstrual cycle, the ovulation takes place approximately on 14th day.

Reason R: Rapid secretion of LH in the middle of menstrual cycle induces rupture of Graafian follicle and thereby the release of ovum.

In the light of the above statements, choose the most appropriate answer from the options given below.

(1) **A** is correct but **R** is not correct.

(2) **A** is not correct but **R** is correct.

(3) Both **A** and **R** are correct and **R** is the correct explanation of **A**.

(4) Both **A** and **R** are correct but **R** is NOT the correct explanation of **A**.

Answer (3)

Sol. The correct answer is option (3), because in a 28 days menstrual cycle of a human female, rapid secretion of LH leading to its maximum level during the mid-cycle (14th day) called LH surge induces the rupture of Graafian follicle and thereby the release of ovum (ovulation).

Hence, both (A) and (R) are correct and (R) is the correct explanation of (A).

165. Match List-I with List-II with respect to convergent evolution:

	List-I		**List-II**
A.	Lemur	I.	Flying phalanger
B.	Bobcat	II.	Numbat
C.	Anteater	III.	Spotted cuscus
D.	Flying squirrels	IV.	Tasmanian tiger cat

Choose the **correct** answer from the options given below:

(1) A-III, B-IV, C-II, D-I

(2) A-III, B-II, C-IV, D-I

(3) A-IV, B-III, C-II, D-I

(4) A-IV, B-II, C-III, D-I

Answer (1)

Sol. The correct answer is option (1), because

- Lemur is a placental mammal, shows convergent evolution with spotted cuscus which is an Australian marsupial.
- Bobcat is a placental mammal, shows convergent evolution with Tasmanian tiger cat which is an Australian marsupial.
- Anteater is a placental mammal, shows convergent evolution with Numbat which is an Australian marsupial.
- Flying squirrel is a placental mammal, shows convergent evolution flying Phalanger which is Australian marsupial.

166. Match **List-I** with **List-II**.

	List-I		**List-II**
A.	Cells are metabolically active and proliferate	I.	G_2 phase
B.	DNA replication takes place	II.	G_1 phase
C.	Proteins are synthesised	III.	G_0 phase
D.	Quiescent stage with metabolically active cells	IV.	S phase

Choose the **correct** answer from the options given below:

(1) A-IV, B-II, C-III, D-I
(2) A-I, B-III, C-IV, D-II
(3) A-I, B-I, C-III, D-IV
(4) A-II, B-IV, C-I, D-III

Answer (4)

Sol. (1) During G_1 phase the cell is metabolically active and continuously grows but does not replicate its DNA.

(2) S or synthesis phase marks the period during which DNA synthesis or replication takes place.

(3) During the G_2 phase, proteins are synthesized in preparation for mitosis while cell growth continues.

(4) Cells that do not divide further exit G_1 phase to enter an inactive stage called quiescent stage (G_0) of the cell cycle. Cells in this stage remain metabolically active but no longer proliferate unless called on to do so.

167. Match **List-I** with **List-II**.

	List-I		**List-II**
A.	Migratory flamingoes and resident fish in South American lakes	I.	Interference competition
B.	Abingdon tortoise became extinct after introduction of goats in their habitat	II.	Competitive release
C.	*Chathamalus* expands its distributional range in the absence of *Balanus*	III.	Resource Partitioning
D.	Five closely related species of Warblers feeding in different locations on same tree	IV.	Interspecific competition

Choose the **correct** answer from the options given below:

(1) A-I, B-IV, C-III, D-II
(2) A-IV, B-I, C-II, D-III
(3) A-III, B-1, C-II, D-IV
(4) A-II, B-IV, C-III, D-I

Answer (2)

Sol. (1) In some shallow south American lakes, visiting flamingoes and resident fishes compete for their common food *i.e.*, their is interspecific competition.

(2) The Abingdon tortoise in Galapagos Islands become extinct within a decade after goats were introduced on the island, apparently due to the greater browsing efficiency of the goats this is an example of interference competition.

(3) The larger and competitively superior barnacle *Balanus* dominates the intertidal areas and excludes the smaller barnacle *Chathamalus* from that zone.

(4) If two species compete for the same resource, they could avoid competition by choosing for example related species of warblers living on the same tree were able to avoid competition and coexist due to behavioural difference in their foraging activities.

168. Match **List-I** with **List-II** relating to microbes and their products:

	List-I (Microbes)		**List-II (Products)**
A.	*Streptococcus*	I.	Citric acid
B.	*Trichoderma polysporum*	II.	Clot buster
C.	*Monascus purpureus*	III.	Cyclosporin A
D.	*Aspergillus niger*	IV.	Statins

Choose the **correct** answer from the options given below:

(1) A-II, B-III, C-IV, D-I
(2) A-I, B-II, C-III, D-IV
(3) A-I, B-III, C-II, D-IV
(4) A-I, B-IV, C-II, D-III

Answer (1)

Sol.
- Streptokinase is produced by *Streptococcus* and is used as a clot buster for removing clots from the blood vessels of patients who have undergone myocardial infarction leading to heart attack.
- Cyclosporin A, that is used as an immuno-suppressive agent in organ-transplant patients, it is produced by the fungus *Trichoderma polysporum*
- Statins produced by *Monascus purpureus* have been commercialized as blood-cholesterol lowering agent.
- Citric acid is produced by *Aspergillus niger*

169. Match **List-I** with **List-II**.

	List-I		**List-II**
A.	F_1 Particles	I.	Chromosomes
B.	Histones	II.	Cilia
C.	Axoneme	III.	Golgi apparatus
D.	Cisternae	IV.	Mitochondria

Choose the **correct** answer from the options given below:

(1) A-II, B-I, C-IV, D-III
(2) A-IV, B-I, C-II, D-III
(3) A-IV, B-I, C-III, D-II
(4) A-IV, B-III, C-I, D-II

Answer (2)

Sol. F_1 particles or oxysomes are found on the inner face of the inner membrane of mitochondria.

Chromatin fibres condenses to form chromosomes.

Chromatin is essentially composed of DNA and basic histone proteins.

Core of cilia is known as axoneme.

In golgi complex cisternae are sac like structure.

A-IV, B-I, C-II, D-III

170. Match **List-I** with **List-II** relating to examples of various kind of IUDs and barrier:

	List-I		**List-II**
A.	Copper releasing IUD	I.	Vaults
B.	Non-medicated IUD	II.	Multiload 375
C.	Contraceptive barrier	III.	LNG-20
D.	Hormone releasing IUD	IV.	Lippes loop

Choose the **correct** answer from the options given below:

(1) A-II, B-IV, C-III, D-I

(2) A-IV, B-III, C-I, D-II

(3) A-II, B-I, C-III, D-IV

(4) A-II, B-IV, C-I, D-III

Answer (4)

Sol. The correct answer is option (4) because

- Multiload 375 is a copper releasing IUD which suppresses sperm motility and fertilizing capacity of sperms.
- Lippes loop is a non-medicated intra uterine device.
- Vaults are barrier type of contraceptives which prevent physical meeting of ovum and sperms.
- LNG-20 is a hormone releasing IUD that makes the uterus unsuitable for implantation and the cervix hostile to the sperms.

Hence the correct matches are

A. Copper releasing IUD - Multiload 375

B. Non-medicated IUD - Lippes loop

C. Contraceptive barrier - Vaults

D. Hormone releasing IUD - LNG-20

171. Given below are two statements:

Statement I: Antibiotics are chemicals produced by microbes that kill other microbes.

Statement II: Antibodies are chemicals formed in body that eliminate microbes.

In the light of the above statements, choose the most appropriate answer from the options given below.

(1) **Statement I** is correct but **Statement II** is incorrect

(2) **Statement I** is incorrect but **Statement II** is correct

(3) Both **Statement I** and **Statement II** are correct

(4) Both **Statement I** and **Statement II** are incorrect

Answer (3)

Sol. The correct answer is option (3) as both **statement I** and **statement II** are correct.

Antibiotics are chemicals produced by microorganisms.

Antibiotics have the capacity to inhibit the growth and eventually destroy bacterial and other microorganisms in low concentration. Thus, **statement I** is correct.

Antibodies are immunoglobulins produced in the body in response to any attack from pathogens. Antibodies facilitate killing of microbes by various mechanisms and provide immunity to the body. Thus, **statement II** is also correct.

172. Arrange the following parts in human Mammary gland, traversing the route of milk ejection.

A. Mammary duct
B. Lactiferous duct
C. Mammary alveolus
D. Ampulla
E. Mammary tubule

Choose the **correct** answer from the options given below:

(1) D → C → E → A → B

(2) C → E → B → A → D

(3) C → E → A → D → B

(4) A → C → E → D → B

Answer (3)

Sol. The correct answer is Option (3) as the correct route of milk ejection *via* mammary glands in human is:

Mammary alveolus → Mammary tubule → Mammary duct → Mammary ampulla → Lactiferous duct

In the question, the given structures are represented as:-

C → E → A → D → B (given in option 3)

The other option *i.e.*, (1), (2) and (4) are incorrect as they represent the wrong pathway.

173. Which of the following are correct about *Eco*RI?

A. Cut the DNA with blunt end
B. Cut the DNA with sticky end
C. Recognise a specific palindromic sequence
D. Cut the DNA between the base G and A when encounters the DNA sequence 'GAATTC'
E. Exonuclease

Choose the **correct** answer from the options given below:

(1) B, C, E only

(2) A, D, E only

(3) A, C, D only

(4) B, C, D only

Answer (4)

Sol. The correct answer is option (4) as

*Eco*RI does not cut the DNA with blunt ends. Instead, it cuts the DNA with sticky / cohesive / staggered ends on each strand.

*Eco*RI is a restriction endonuclease that recognises a specific palindromic sequence and cuts at a specific site within the DNA, known as the restriction site. It is not an exonuclease as exonucleases remove nucleotides from the free ends of the DNA.

The recognition sequence for *Eco*RI is $\begin{array}{l} 5'-G^{\downarrow}-A-A-T-T-C-3' \\ 3'-C-T-T-A-A_{\uparrow}-G-5' \end{array}$ and it cuts the DNA between bases G and A only when the sequence GAATTC is present in the DNA.

Therefore, 'A' and 'E' represent incorrect features about *Eco*RI, whereas 'B', 'C' and 'D' are correct features of *Eco*RI.

The other options, *i.e.*, (1), (2) and (3) are incorrect as they represent incorrect combinations of features w.r.t. *Eco*RI.

174. Which of the following is/are present in female cockroach?

A. Collateral gland
B. Mushroom gland
C. Spermatheca
D. Anal style
E. Phallic gland

Choose the most appropriate answer from the options given below:

(1) B and D only
(2) B and E only
(3) A only
(4) A and C only

Answer (4)

Sol. The correct answer is option (4) as

A. Collateral gland — Present in female cockroaches
It is a pair of gland that secrete the hard egg case or ootheca

B. Mushroom gland — Absent in female cockroaches
Present in males in the 6th to 7th abdominal segments

C. Spermatheca — Present in female cockroaches in the 6th abdominal segment

D. Anal style — Absent in female cockroaches
Present in males and project backwardly from 9th sternum

E. Phallic gland — Absent in female cockroaches
Present in males as a large club shaped gland located below the ejaculatory duct and reaches anteriorly up to the 5th abdominal segment.

Thus, only structures represented by 'A' and 'C' are present in female cockroaches.

Whereas, structures indicated by 'B', 'D' and 'E' are present in males.

Options (1) and (2) are incorrect as these structures are present in males.

Option (3) is incorrect as it represents only a single structure which is present in female cockroaches.

175. Math List-I with List-II:

	List I		**List II**
A.	Malignant tumors	I.	Destroy tumors
B.	MALT	II.	AIDS
C.	NACO	III.	Metastasis
D	α-Interferons	IV.	Lymphoid tissue

Choose the correct answer from the options given below:

(1) A-III, B-IV, C-II, D-I
(2) A-IV, B-III, C-II, D-I
(3) A-III, B-IV, C-I, D-II
(4) A-III, B-I, C-IV, D-II

Answer (1)

Sol. The correct answer is option (1) as:

A.	Malignant tumors	–	Exhibit the property of metastasis
B.	MALT	–	Mucosa Associated Lymphoid Tissue
C.	NACO	–	National AIDS Control Organisation
D.	α -Interferons	–	Biological response modifiers given to cancer patients that activate their immune system and help in destroying the tumor.

Thus, correct match is, A-III, B-IV, C-II, D-I and therefore the correct answer is option (1).

The other options *i.e.*, (2), (3) and (4) are incorrect as they represent mismatches.

176. Open Circulatory system is present in:

(1) *Palaemon, Nereis, Balanoglossus*

(2) *Hirudinaria, Bombyx, Salpa*

(3) *Anopheles, Limax, Limulus*

(4) *Pheretima, Musca, Pila*

Answer (3)

Sol. The correct answer is option (3) as *Anopheles* (Arthropods), *Limax* (Mollusc) and *Limulus* (Arthropods) have an open circulatory system.

Option (1) is incorrect as *Nereis* (Annelid) has a closed circulatory system.

Option (2) is incorrect as *Hirudinaria* (Annelid) has a closed circulatory system.

Option (4) is incorrect as *Pheretima* (Annelid) has a closed circulatory system.

Arthropods (*Palaemon, Bombyx, Musca*) have an open circulatory system.

Hemichordates (*Balanoglossus*) have an open circulatory system.

177. In which of the following connective tissues, the cells secrete fibres of collagen or elastin?

A. Cartilage B. Done C. Adipose tissue

D. Blood E. Areolar tissue

Choose the **most appropriate** answer from the options given below :

(1) B, C, D and E only (2) A, B, C and E only

(3) B, C and D only (4) A, C and D only

Answer (2)

Sol. The correct answer is option (2) as blood does not contain fibre secreting cells called as fibroblasts.

Whereas, cartilage, bone, adipose tissue and areolar tissue contain cells that secrete fibres of collagen on elastin or structural protein.

The other options (1), (3) and (4) are incorrect as they mention blood which lacks fibroblasts.

178. Which of the following pairs is an **incorrect** match?

(1) Annelids and arthropods-Bilateral symmetry

(2) Sponges-Acoelomates

(3) Coelenterates and Ctenophores-Radial symmetry

(4) Platyhelminthes-Diploblastic organisation

Answer (4)

Sol. The correct answer is option (4) as it represents an incorrect match because platyhelminthes are triploblastic organisms; not diploblastic.

Option (1) represents the correct match as annelids and arthropods exhibit bilateral symmetry.

Option (2) represents the correct match as sponges are acoelomates.

Option (3) represents the correct match as coelenterates and ctenophores exhibit radial symmetry.

Hence, option (1), (2) and (3) cannot be the answer.

179. Match **List-I** with **List-II**:

	List-I		**List-II**
A.	Residual Volume	I.	Maximum volume of air that can be breathed in after forced expiration
B.	Vital Capacity	II.	Volume of air inspired or expired during normal respiration
C.	Expiratory Capacity	III.	Volume of air remaining in lungs after forcible expiration
D.	Tidal Volume	IV.	Total volume of air expired after normal inspiration

Choose the **correct** answer from the options given below:

(1) A-IV, B-III, C-II, D-I

(2) A-II, B-IV, C-I, D-III

(3) A-III, B-I, C-IV, D-II

(4) A-I, B-II, C-III, D-IV

Answer (3)

Sol. Option (3) is the answer of this question because correct match is A-III, B-I, C-IV, D-II.

Option (1), (2) and (4) are incorrect because they are not correctly matched.

Residual volume – Volume of air remaining in lungs after forcible expiration.

Vital capacity – Maximum volume of air that can be breathed in after forced expiration.

Expiratory Capacity – Total volume of air expired after normal inspiration.

Tidal volume – Volume of air inspired or expired during normal respiration.

180. Match **List-I** with **List-II**:

	List-I		**List-II**
A.	Living Fossil	I.	Elongated canine teeth
B.	Connecting Link	II.	Vermiform appendix
C.	Vestigial Organ	III.	*Echidna*
D.	Atavism	IV.	*Latimeria*

Choose the **correct** answer from the options given below:

(1) A-IV, B-III, C-II, D-I

(2) A-IV, B-II, C-III, D-I

(3) A-IV, B-III, C-I, D-II

(4) A-III, B-IV, C-I, D-II

Answer (1)

Sol. The correct answer is option (1) because:

- *Latimeria* is a living fossil, it is a bony fish, so (A) matches with (IV).
- *Echidna* is the connecting link between the reptiles and the mammals, so (B) matches with (III).
- Vestigial organs are remnants of organs which were complete and functional in the ancestral forms. The vermiform appendix of man is a vestigial organ. So, (C) matches with (II).
- Atavism is a trait of distant ancestors that reappears in the modern day, *e.g.,* elongated canine teeth in humans. So, (D) matches with (I).

Options (2), (3) and (4) are incorrect as (A), (B), (C) and (D) have incorrect matches in them.

181. Match **List-I** with **List -II**

	List-I		**List-II**
A.	Schwann cells	I.	Neurotransmitter
B.	Synaptic knob	II.	Cerebral cortex
C.	Bipolar neurons	III.	Myelin sheath
D.	Multipolar neurons	IV.	Retina

Choose the **correct** answer from the options given below:

(1) A-III, B-I, C-IV, D-II

(2) A-I, B-IV, C-II, D-III

(3) A-IV, B-III, C-II, D-I

(4) A-II, B-III, C-I, D-IV

Answer (1)

Sol. The correct answer is option (1) because

- The myelinated nerve fibres are enveloped with Schwann cells, which form a myelin sheath around the axon. So, (A) matches with (III)
- Synaptic knob possess synaptic vesicles containing chemicals called neurotransmitters. So, (B) matches with (I)
- Bipolar neurons have one axon and one dendrite, found in the retina of eye. So, (C) matches with (IV)
- Multipolar neurons have one axon and two or more dendrites, found in the cerebral cortex. So, (D) matches with (II)

Option (2), (3) and (4) are incorrect as they have mismatches for (A), (B), (C) and (D)

182. Diuresis is prevented by:

(1) Renin from JG cell via switching off the osmoreceptors

(2) ANF from atria of the heart

(3) Aldosterone from adrenal medulla

(4) Vasopressin from Neurohypophysis

Answer (4)

Sol. The correct answer is option (4) because,

- Diuresis is prevented by vasopressin or anti-diuretic hormone from neurohypophysis or posterior pituitary. When there is excessive loss of fluid from the body the secretion of, ADH facilitates water reabsorption from latter part of renal tubules.
- Option (1) is incorrect because renin from JG cells convert angiotensinogen in blood to angiotensin I and further to angiotensin II; which is a powerful vasoconstrictor and increases the glomerular blood pressure and thereby GFR.
- Option (2) is incorrect because ANF causes vasodilation and thereby decrease GFR.
- Option (3) is incorrect because aldosterone is released from adrenal cortex and causes reabsorption of Na^+ and water from distal parts of renal tubules.

183. Following is the list of STDs. Select the diseases which are not completely curable.

A. Genital warts
B. Genital herpes
C Syphilis
D Hepatitis-B
E Trichomoniasis

Choose the correct answer from the options given below:

(1) A and D only
(2) B and D only
(3) A and C only
(4) D and E only

Answer (2)

Sol. The correct answer is option (2) -B and D only because except for hepatitis -B, genital herpes and HIV infections, other sexually transmitted diseases are completely curable, if detected early and treated properly.

- Genital warts, syphilis and trichomoniasis are completely curable STDs upon proper detection and treatment.
- Option (1) is incorrect as it includes genital warts
- Option (3) is incorrect as it includes genital warts and syphilis.
- Option (4) is incorrect as it includes trichomoniasis.

Genital warts, genital herpes and hepatitis -B are viral STDs, syphilis is a bacterial and trichomoniasis is a protozoan STD.

184. What is the correct order (old to recent) of periods in Paleozoic era?

(1) Silurian, Devonian, Permian, Carboniferous
(2) Silurian, Devonian, Carboniferous, Permian
(3) Permian, Devonian, Silurian, Carboniferous
(4) Silurian, Carboniferous, Permian, Devonian

Answer (2)

Sol. The correct answer is option (2) as the correct order (from old to recent) of periods in Paleozoic era is

Silurian, Devonian, Carboniferous, Permian

- Option (1) is incorrect because Permian, is mentioned before (carboniferous).
- Option (3) is incorrect because it is mentioned that Permian is the oldest period of Paleozoic era.
- Option (4) is incorrect because it is mentioned that Devonian is the recent period of Paleozoic era.

185. 'Lub' sound of Heart is caused by the_____.

(1) closure of the semilunar valves
(2) opening of tricuspid and bicuspid valves
(3) opening of the semilunar valves
(4) closure of the tricuspid and bicuspid valves

Answer (4)

Sol. The correct answer is option (4) because LUB is the first heart sound and it is produced by closing of AV valves; (tricuspid valve in between right atrium and right ventricle) and (bicuspid /mitral valve in between left atrium and left ventricle), during ventricular systole.

- Option (1) is incorrect as closure of the semilunar valves produce the second heart sound called 'DUB'.
- Option (2) is incorrect because opening of valves are not responsible for production of heart sounds 'LUB' and 'DUB'.
- Option (3) is incorrect because opening of semilunar valves does not produce only heart sounds.

SECTION-B

186. Match List-I with List-II relating to human female external genitalia.

	List I (Structures)		**List II (Features)**
A.	Mons pubis	I.	A fleshy fold of tissue surrounding the vaginal opening
B.	Clitoris	II.	Fatty cushion of cells covered by skin and hair
C.	Hymen	III.	Tiny finger-like structure above labia minora
D.	Labina majora	IV.	A thin membrane-like structure covering vaginal opening

Choose the correct answer from the option given below :

(1) A-II, B-III, C-IV, D-I
(2) A-IV, B-III, C-II, D-I
(3) A-I, B-IV, C-III, D-II
(4) A-II, B-III, C-I, D-IV

Answer (1)

Sol. The correct answer is option (1) because

- Mons pubis is a cushion of fatty tissue covered by skin and pubic hair. So (A) matches with (II).
- Clitoris is a tiny finger like structure which lies at the upper junction of the two labia minora above the urethral opening. So, (B) matches with (III)
- Hymen is a membrane which partially covers the opening of vagina., So (C) matches with (IV)
- Labia majora are fleshy folds of tissue which extends down from the mons pubis and surround the vaginal opening. So, (D) matches with (I)

Other options (2), (3) and (4) are incorrect as they represent mismatches for (A), (B), (C) and (D)

187. Aneuploidy is a chromosomal disorder where chromosome number is not the exact copy of its haploid set of chromosomes, due to :

A. Substitution
B. Addition
C. Deletion
D. Translocation
E. Inversion

Choose the **most appropriate** answer from the options given below :

(1) C and D only
(2) D and E only
(3) A and B only
(4) B and C only

Answer (4)

Sol. Failure of segregation of chromatids during cell division-cycle results in the gain or loss of chromosome called aneuploidy.

Aneuploidy occurs due to addition or deletion.

Hence only (B) and (C) are correct

188. Given below are two statements :

Statement I : RNA interference takes place in all Eukaryotic organisms as method of cellular defense.

Statement II : RNAi involves the silencing of a specific mRNA due to a complementary single-stranded RNA molecule that binds and prevents translation of mRNA

In the light of the above statements, choose the **correct** answer from the options given below.

(1) **Statement I** is true but **Statement II** is false.

(2) **Statement I** is false but **Statement II** is true.

(3) Both **Statement I** and **Statement II** are true.

(4) Both **Statement I** and **Statement II** are false.

Answer (1)

Sol. The correct answer is option (1) because **Statement I** is correct which states that RNA interference takes place in all eukaryotic organisms as method of cellular defense and **Statement II** is incorrect which states that RNAi involved the silencing of a specific mRNA due to a complementary ssRNA molecule that binds and prevents translation of mRNA.

In **statement II**, it should be complementary dsRNA molecule that is involved in silencing of a specific mRNA.

Options (2), (3) and (4) are incorrect as they represent wrong answer.

189. Identify the wrong statements :

(A) Erythropoietin is produced by juxtaglomerular cells of the kidney

(B) Leydig cells produce Androgens

(C) Atrial Natriuretic factor, a peptide hormone is secreted by the seminiferous tubules of the testes

(D) Cholecystokinin is produced by gastrointestinal tract

(E) Gastrin acts on intestinal wall and helps in the production of pepsinogen

Choose the **most appropriate** answer from the options given below :

(1) (D) and (E) only

(2) (A) and (B) only

(3) (C) and (E) only

(4) (A) and (C) only

Answer (3)

Sol. The correct answer is option (3), (C) and (E) only as both are wrong statements.

- Atrial natriuretic factor, a peptide hormone is secreted from the atria of the heart not by the seminiferous tubules of the testes.
- Gastrin acts on the gastric glands not on the intestinal wall and stimulates the secretion of hydrochloric acid and pepsinogen.

Rest statements (A), (B) and (D) are correct statements.

Option (1), (2) and (4) are incorrect because they have either one or two correct statements.

190. Following are the steps involved in the process of PCR.

A. Annealing

B. Amplification (~1 billion times)

C. Denaturation

D. Treatment with Taq polymerase and deoxynucleotides

E. Extension

Choose the correct sequence of steps of PCR from the options given below :

(1) C → A → D → E → B

(2) A → B → E → D → C

(3) A → C → E → D → B

(4) D → B → E → C → A

Answer (1)

Sol. The correct answer is option (1) as the correct sequence of steps involved in the process of PCR are :

(C) Denaturation

(A) Annealing

(D) Treatment with *Taq* polymerase and deoxynucleotides

(E) Extension

(B) Amplification (~1 billion times).

That is C → A → D → E → B

Option (2), (3) and (4) are incorrect as they represent incorrect sequence.

191. Given below are two statements:

Statements I: Concentrated urine is formed due to counter current mechanism in nephron.

Statement II: Counter current mechanism helps to maintain osmotic gradient in the medullary interstitium.

In the light of the above statements, choose the most appropriate answer from the options given below.

(1) **Statement I** is correct but **Statement II** is incorrect.

(2) **Statement I** is incorrect but **Statement II** is correct.

(3) Both **Statement I** and **Statement II** are correct.

(4) Both **Statement I** and **Statement II** are incorrect.

Answer (3)

Sol. The correct answer is option (3) as mammals have the ability to produce a concentrated urine. The Henle's loop and vasa recta play a significant role in this. The flow of filtrate in the two limbs of Henle's loop as well as flow of blood through the two limbs of vasa recta are in a counter current pattern. The proximity between the Henle's loop and vasa recta, as well as the counter current in them help in maintaining the increasing osmolarity towards the inner medullary interstitium, *i.e.*, from 300 mOsmol L^{-1} in the cortex to about 1200 mOsmol L^{-1} in the inner medulla. So, counter current mechanism of loop of Henle of juxtamedullary nephron participates in concentration of urine.

192. Given below are two statements:

Statement I: Concentrically arranged cisternae of Golgi complex are arranged near the nucleus with distinct convex cis or maturing and concave *trans* or forming face.

Statement II: A number of proteins are modified in the cisternae of Golgi complex before they are released from *cis* face.

In the light of the above statements, choose the **correct** answer from the option given below.

(1) **Statement I** is true but **Statement II** is false.

(2) **Statement I** is false but **Statement II** is true.

(3) Both **Statement I** and **Statement II** are true

(4) Both **Statement I** and **Statement II** are false

Answer (4)

Sol. The Golgi cisternae are concentrically arranged near the nucleus with distinct convex *cis* or the forming face and concave *trans* or the maturing face.

A number of proteins synthesised by ribosomes on the endoplasmic reticulum are modified in the cisternae of the Golgi apparatus before they are released from its *trans* face.

Hence the correct answer is option (4).

193. Match **List-I** with **List-II**:

	List I		**List II**
A.	Parturition	I.	Several antibodies for new-born babies
B.	Placenta	II.	Collection of ovum after ovulation
C.	Colostrum	III.	Foetal ejection reflex
D.	Fimbriae	IV.	Secretion of the hormone hCG

Choose the correct answer from the option given below:

(1) A-III, B-IV, C-I, D-II

(2) A-I, B-IV, C-II, D-III

(3) A-II, B-III, C-IV, D-I

(4) A-III, B-IV, C-II, D-I

Answer (1)

Sol. The correct answer is option (1) as

- Parturition is induced by a complex neuroendocrine mechanism. The signals for parturition originate from the fully developed foetus and the placenta that induce mild uterine contractions called foetal ejection reflex.
- Placenta acts as an endocrine tissue and produces several hormones like hCG, hPL estrogens, progestogens, *etc*.
- The milk produced during the initial few days of lactation is called colostrum that contains several antibodies absolutely necessary to develop resistance for the new-born babies.

Fimbriae helps in collection of the ovum after ovulation.

194. Given below are two statements: One is labelled as **Assertion A** and the other is labelled as **Reason R**.

Assertion A: Members of subphylum vertebrata possess notochord during the embryonic period. The notochord is replaced by a cartilaginous or bony vertebral column in the adult**.**

Reason R: Thus all chordates are vertebrates not all vertebrates are chordates.

In the light of the above statements choose the correct answer from the option given below.

(1) **A** is true but **R** is false.

(2) **A** is false but **R** is true

(3) Both **A** and **R** are true and **R** is the correct explanation of **A**.

(4) Both **A** and **R** are true but **R** is NOT the correct explanation of **A**.

Answer (1)

Sol. The correct answer is option (1) as Phylum Chordata is divided into three subphyla: Urochrodata, Cephalochordata and Vertebrata. The members of subphylum Vertebrata possess notochord during the embryonic period. The notochord is replaced by a cartilaginous or bony vertebral column in the adult. Thus, all vertebrates are chordates but all chordates are not vertebrates.

195. The mother has A+ blood group the father has B+ and the child is A+. What can be the possibility of genotypes of all three, respectively?

(A) I^AI^A | I^Bi | I^Bi

(B) I^AI^A | I^Bi | I^Ai

(C) I^Bi | I^AI^A | I^AI^B

(D) I^AI^A | I^BI^B | I^Ai

(E) I^Ai | I^Bi | I^Ai

Choose the **correct** answer from the option given below:

(1) C and D

(2) D and A

(3) A and B

(4) B and E

Answer (4)

Sol. The child blood group is (A^+) that means he must have received (i) allele from the father i.e. the father genotype is (I^Bi).

While mother can have I^AI^A or I^Ai genotype.

So, the possible genotypes of all three i.e. mother, father and child respectively would be either

(B) I^AI^A | I^Bi | I^Ai

(E) I^Ai | I^Bi | I^Ai

196.

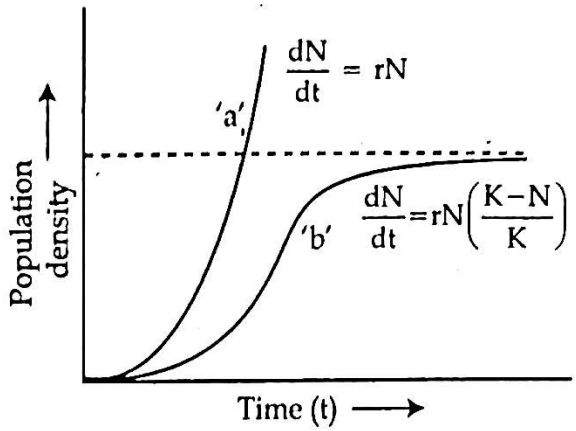

What do 'a' and 'b' represent in the following population growth curve?

(1) 'a' represents exponential growth when responses are not limiting the growth; and 'b' represents logistic growth when responses are limiting the growth.

(2) 'a' represents logistic growth when responses are not limiting the growth; 'b' represents exponential growth when responses are limiting the growth.

(3) 'a' represents carrying capacity and 'b' shows logistic growth when responses are limiting the growth.

(4) 'a' represents exponential growth when responses are not limiting the growth and 'b' shows carrying capacity.

Answer (1)

Sol. The given graph represents the population growth curve where 'a' represents exponential growth when responses are not limiting the growth which forms a J-shaped curve and 'b' represents logistic growth when responses are limiting the growth which forms an S-shaped curve.

197. Select the correct statements regarding mechanism of muscle contraction.

A. It is initiated by a signal sent by CNS via sensory neuron.

B. Neurotransmitter generates action potential in the sarcolemma.

C. Increased Ca^{++} level leads to the binding of calcium with troponin on action filaments.

D. Masking of active site for actin is activated.

E. Utilising the energy from ATP hydrolysis to form cross bridge.

Choose the most appropriate answer from the options given below:

(1) B, C and E only

(2) C, D and E only

(3) A and D only

(4) B, D and E only

Answer (1)

Sol. The correct answer is option (1) as muscle contraction is initiated by a signal sent by the CNS *via* a motor neuron. A neural signal reaching the neuromuscular junction releases a neurotransmitter (acetylcholine) which generates an action potential in the sarcolemma. This spreads through the muscle fibre and causes the release of Ca^{2+} into the sarcoplasm. Increase in Ca^{2+} level leads to the binding of calcium with a subunit of troponin on actin filaments and thereby remove the masking of active sites for myosin. Utilising the energy from ATP hydrolysis, the myosin head now binds to the exposed active sites on actin to form a cross bridge.

198. Match List I with List II :

	List - I		List – II
A.	Squamous Epithelium	I.	Goblet cells of alimentary canal
B.	Ciliated Epithelium	II.	Inner lining of pancreatic ducts
C.	Glandular Epithelium	III.	Walls of blood vessels
D.	Compound Epithelium	IV.	Inner surface of Fallopian tubes

Choose the correct answer from the options given below :

(1) A-II, B-III, C-I, D-IV
(2) A-II, B-IV, C-III, D-I
(3) A-III, B-I, C-II, D-IV
(4) A-III, B-IV, C-I, D-II

Answer (4)

Sol. The correct answer is option (4) as

- The simple squamous epithelium is involved in functions like forming a diffusion boundary and is found in the walls of blood vessels.
- The main function of ciliated epithelium is to move particles in a specific direction over the epithelium and is present in the inner surface of fallopian tubes.
- Goblet cells of the alimentary canal are examples of unicellular glands which consist of isolated glandular cells.
- Compound epithelium is made of more than one layer of cells and is found in the inner lining of pancreatic ducts.

199. Match List I with List II :

	List - I		List – II
A.	B-Lymphocytes	I.	Passive immunity
B.	Interferons	II.	Cell mediated immunity
C.	T-Lymphocytes	III.	Produce an army of proteins in response to pathogens
D.	Colostrum	IV.	Innate immunity

Choose the correct answer from the options given below :

(1) A-I, B-IV, C-II, D-III
(2) A-IV, B-II, C-III, D-I
(3) A-III, B-IV, C-II, D-I
(4) A-II, B-IV, C-I, D-III

Answer (3)

Sol. The correct answer is option (3) as

- The B-lymphocytes produce an army of proteins in response to pathogens into our blood to fight with them. These proteins are called antibodies.
- Interferons belong to the cytokine barrier of innate immunity, which protect non-infected cells from further viral infection.
- T-lymphocytes mediate cell mediated immunity.
- Colostrum provides natural passive immunity to the infant.

200. Given below are two statements: One is labelled as Assertion A and the other is labelled as Reason R.

Assertion A: During the transportation of gases, about 20-25 percent of CO_2 is carried by Haemoglobin as carbamino-haemoglobin.

Reason R: This binding is related to high pCO_2 and low pO_2 in tissues.

In the light of the above statements, choose the correct answer from the options given below.

(1) A is true but R is false.

(2) A is false but R is true.

(3) Both A and R are true and R is the correct explanation of A.

(4) Both A and R are true but R is NOT the correct explanation of A.

Answer (3)

Sol. The correct answer is option (3) as nearly 20-25 precent of CO_2 is transported by RBCs whereas 70 percent of it is carried as bicarbonate. About 7 percent of CO_2 is carried in a dissolved state through plasma.

The binding of CO_2 with haemoglobin is related to the partial pressure of CO_2. pO_2 is a major factor which could affect this binding. When pCO_2 is high and pO_2 is low as in the tissues, more binding of CO_2 occurs. Percentage of a gas transported depends upon its partial pressure. If partial pressure decreases, the transportation of gases also decrease with haemoglobin. So, Reason is the correct explanation of Assertion.

❑ ❑ ❑